Stage 3

Term 4 Week 3

Daily Schedule

	Monday	Tuesday	Wednesday	Thursday	Friday
	Check in	Check in	Check in	Check in	Check in
Morning	Daily 5	Daily 5	Wellbeing Wednesday!	Daily 5	Reading and Comprehension
Middle	Maths	Maths	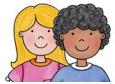 Spend time with family 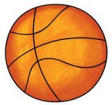 Stay physically active	Maths	Maths
	Brain Break	Brain Break	Do activities you love 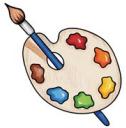	Brain Break	Brain Break
Afternoon	Integrated Unit	Library with Mrs McPhan	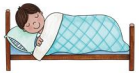 Get enough sleep and rest	Science and Technology (Mr Quigley's Google Classroom)	Integrated Unit

There is nothing in a caterpillar that tells you it is going to be a butterfly.

How am I feeling today?

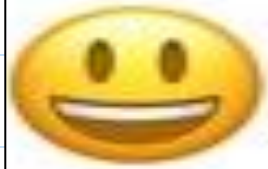	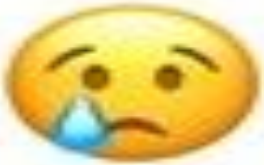	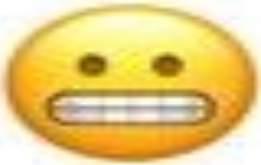	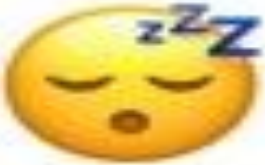	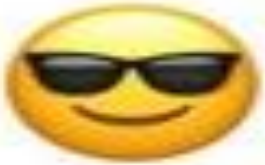

DAILY 5

Week 3

Activities Checklist!!

Quality Work

Make sure you are completing all of the activities and that your work is **quality.**

Set a timer. Work for the **WHOLE** amount of time required.

Check your work before turning it in.

Spelling:

	List	Activity
Tuesday	☐	☐
Thursday	☐	☐
Friday	☐	☐

Work on Writing:

- ☐ Read information
- ☐ Look at examples
- ☐ Research facts
- ☐ Sizzling Starts

To Do

- ☐ Read to self #1 & Reading Response
- ☐ Read to self #2 & Reading Response
- ☐ Listen to Reading
- ☐ Read to Someone

SPELLING

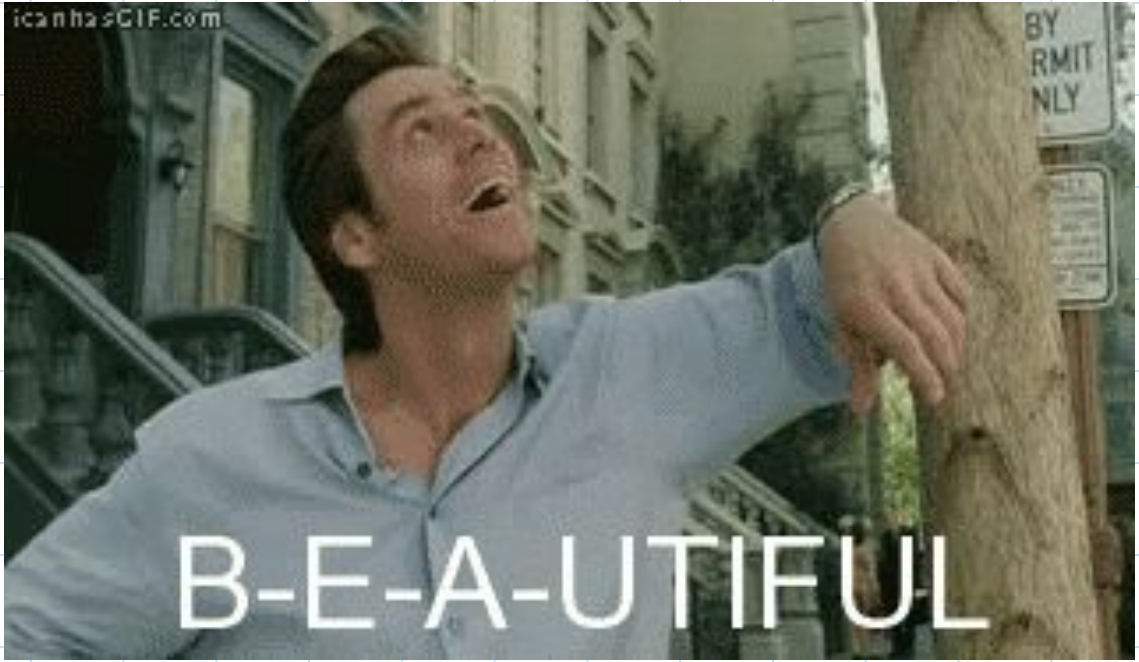

SPELLING INSTRUCTIONS

Monday

1. Read the rule
2. Type and check list words
3. Complete Phonological Activity

Tuesday

1. Type and check list words
2. Complete Morphemic Activity

Thursday

1. Type and check list words
2. Complete Etymological activity

WEEK 1: SPELLING RULE

Phonological	/ee/ sound made by **ie or ei.** Usually, the rule is **i before e except after c.**
Morphemic	• Adding the suffix, **-ful** to the end of a word means it is **"full of something"**. • Adding the suffix, **-less** to the end of a word means it is **"without something"**.
Etymological	gram (Greek) → something that is written or drawn. graph (Greek) → to draw or write.

READ ME

WEEK 1: SPELLING LIST

Sight words	Phonological	Morphemic	Etymological	Theme	Extension
saw	grief	joyless	program	reflection	charming
sing	conceit	hopeful	graphic	challenge	comical
sit	receive	beautiful	phonograph	strength	condone
think	mischievous	hopeless	epigram	limitation	ruffian
us	inconceivable	playful	calligraphy	emotional	trivial

Type your Monday list here...

T4 W3 Phonological spelling activities

Complete the words by using the letters ie or ei.

bel__ve	rec__ve	ach__ve	w__rd
h__ght	rel__ve	n__ce	bel__f
c__ling	for__gn	r__gn	rec__pt

Type your Tuesday list here...

T4 W3 Morphemic spelling activities

Write the base word for these adjectives.

adjective	base word	adjective	base word
skilful	skill	colourless	colour
beautiful		painless	
awful		thoughtless	
wilful		careless	
plentiful		helpless	
fanciful		hopeless	

Type your Thursday list here...

T4 W3 Etymological activity

Match the definitions with the word. Can you think of examples?

1. program 2. graphic 3. phonograph 4. epigram 5. calligraphy

Word	Definition
	relating to visual art, especially involving drawing, engraving, or lettering.
	a short poem, especially a satirical one, with a witty or ingenious ending.
	write computer code,
	also called record player, instrument for reproducing sounds by means of the vibration of a stylus, or needle, following a groove on a rotating disc
	the art of producing decorative handwriting or lettering with a pen or brush.

WORK ON WRITING

Day 1

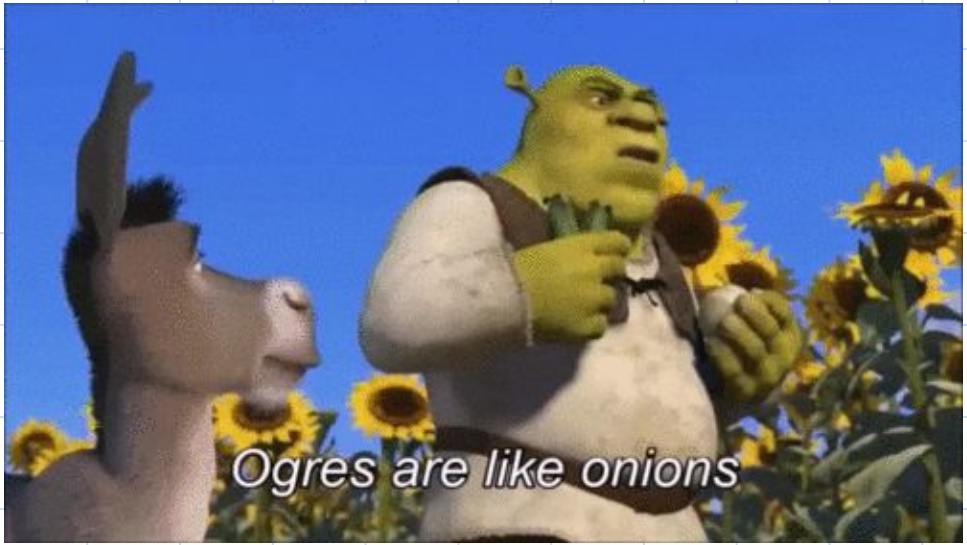

Figurative Language

Find definitions for the following literary devices.	
Simile	
Metaphor	

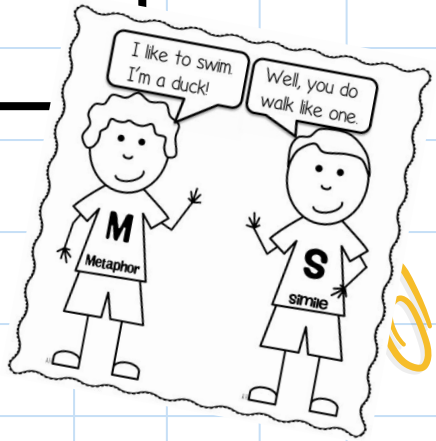

Figurative Language

Excerpt From:

"Speak Now" by Taylor Swift

And she is yelling at a bridesmaid
Somewhere back inside a room
Wearing a gown shaped like a pastry

And the organ starts to play
A song that sounds like a death march.
And I am hiding in the curtains.

She floats down the aisle like a pageant queen.
But I know you wish it was me.

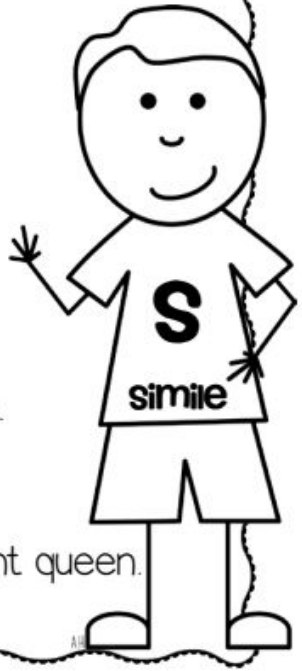

Carefully read the lyrics from the Taylor Swift song.
There are examples of similes and metaphors can you find them all and write them in the table below.

Simile	Metaphor

Figurative Language

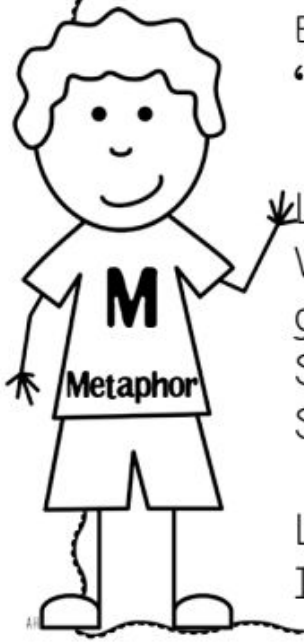

Excerpt From:

"Life is a Highway" by Rascal Flatts

Life's like a road that you travel on
When there's one day here and the next day gone
Sometimes you bend, sometimes you stand
Sometimes you turn your back to the wind

Life is a highway
I wanna ride it all night long

Carefully read the lyrics from the Rascal Flatts song. There are examples of similes and metaphors can you find them all and write them in the table below.

Simile	Metaphor

Song ReSearch

Research current top 50 songs and see if you can find examples of similes and metaphors.
Record the artist and the examples from the song.

Song & Artist	Simile Example	Metaphor Example

WORK ON WRITING

Day 2

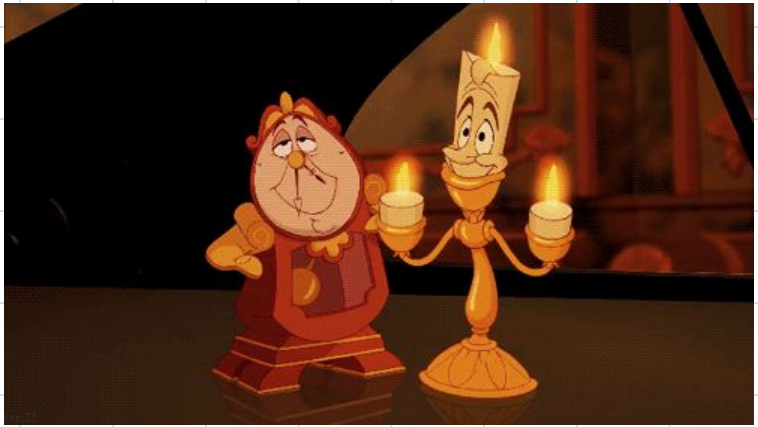

Figurative Language

Find definitions for the following literary devices.	
Hyperbole	
Personification	

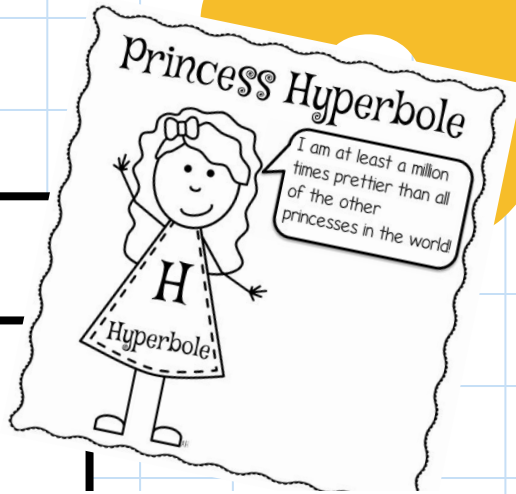

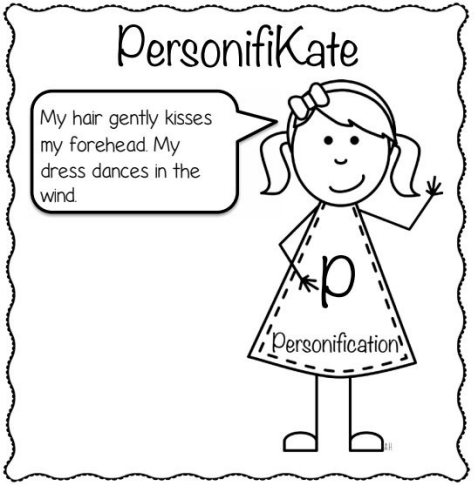

Figurative Language

Excerpt From:

"Just the Way You Are"

by Bruno Mars

Oh, her eyes, her eyes make the stars
look like they're not shining
Her hair, her hair falls perfectly without
her tryin'

And when you smile
The whole world stops and stares for
a while
'Cause girl, you're amazing
Just the way you are

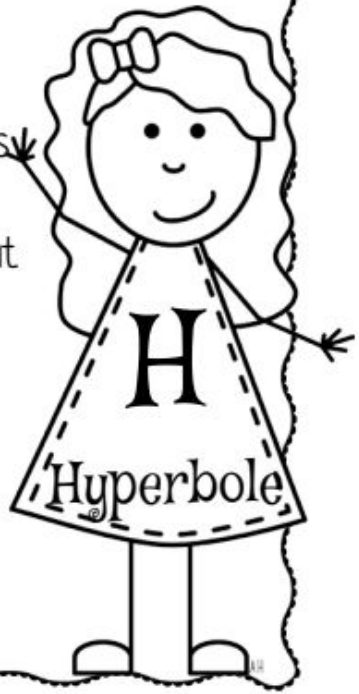

Carefully read the lyrics from the Bruno Mars song.
Can you find the examples of hyperbole in the song?

Figurative Language

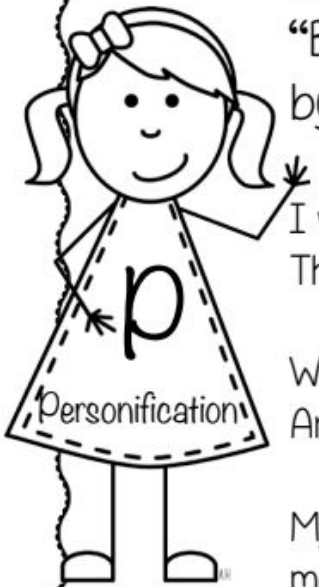

Excerpt From:

"Boulevard of Broken Dreams"
by Green Day

I walk a lonely road
The only one that I have ever known

Where the city sleeps
And I'm the only one and I walk alone

My shadow's the only one that walks beside me

Carefully read the lyrics from the Green Day song. Can you find the examples of personification in the song?

Song ReSearch

Research current top 50 songs and see if you can find examples of similes and metaphors.
Record the artist and the examples from the song.

Song & Artist	Hyperbole	Personification

Song Writing

Using your knowledge of similes, metaphors, personification and hyperboles can you try and write your own lyrics using a range of these figurative language devices.
Write your song in the box below.

Does your song include? ✓

- Simile ☐
- Metaphor ☐
- Hyperbole ☐
- Personification ☐

WORK ON WRITING

Day 3

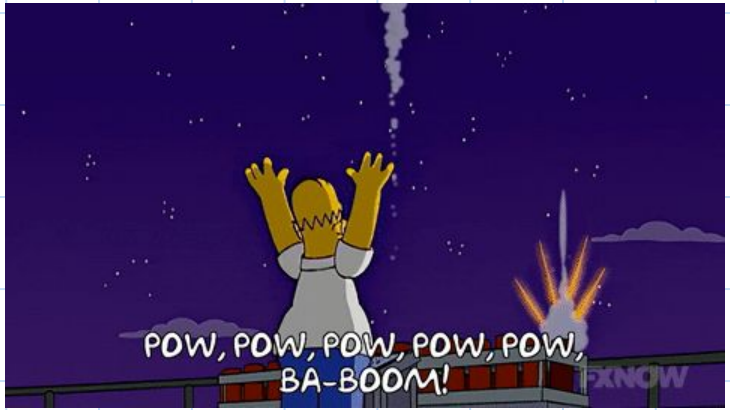

Poetic Sound Devices

Find definitions for the following literary devices.	
Alliteration	
Onomatopoeia	
Consonance	
Assonance	

Poetic Sound Devices

Match the examples with the correct sound devices listed below

I must confess that in my quest I felt depressed and restless ~Thin Lizzy	all mammals named Sam must be clammy	tick-tock, click, clack, drip, drop, sizzle	I have stood still and stopped the sound of feet ~Robert Frost

onomatopoeia alliteration assonance consonance

READ TO SELF

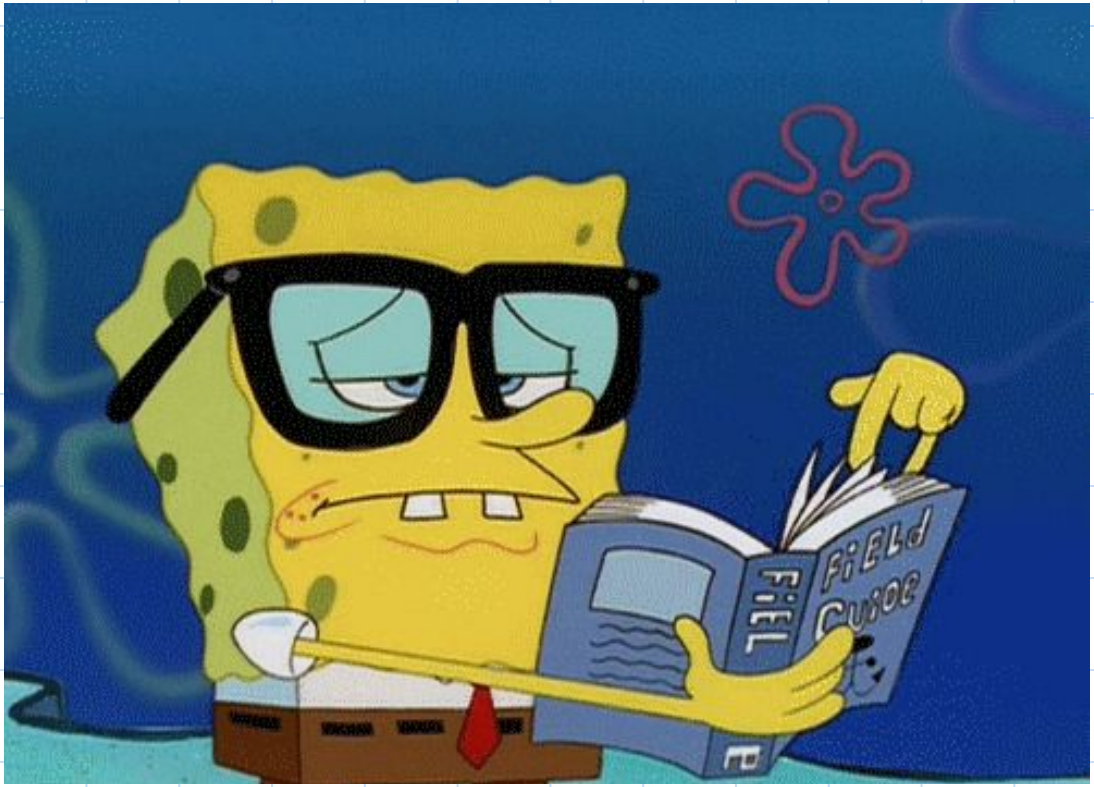

READING INSTRUCTIONS

Twice a week

1. Read for at least 20 minutes - use the timer on the next slide.
2. Record your reading in your reading log, which is also on the next slide.

Complete two reading responses.

1. Choose a reading response
2. Copy the question onto the answer slide, answer the question thoughtfully and in full sentences.

READ TO SELF - READING LOG

DATE	TITLE	AUTHOR	PAGES READ

READ TO SELF - READING RESPONSES

☑ Do you think the title fits the book? Why or why not? What could another title be?	☑ What was the author's purpose for writing this book? What is the genre? Explain your reasoning.	☑ Did you find this book to be interesting and hold your attention? Why or why not?
☑ Do you think this book would make a good movie? What events/characters would you add or remove? Explain.	☑ Who should or should not read this book? (Think: audience) Explain your recommendation.	☑ What is the most important word, sentence or phrase of your book or text? Explain.
☑ Why did you choose to read this story or text? Explain your reasons.	☑ What parts of the book seem most believable? What seems unbelievable? Explain.	☑ How would the text be different if it were told in a different time period?

READING RESPONSES

Think about your answers carefully & write in full sentences.

LISTEN TO READING

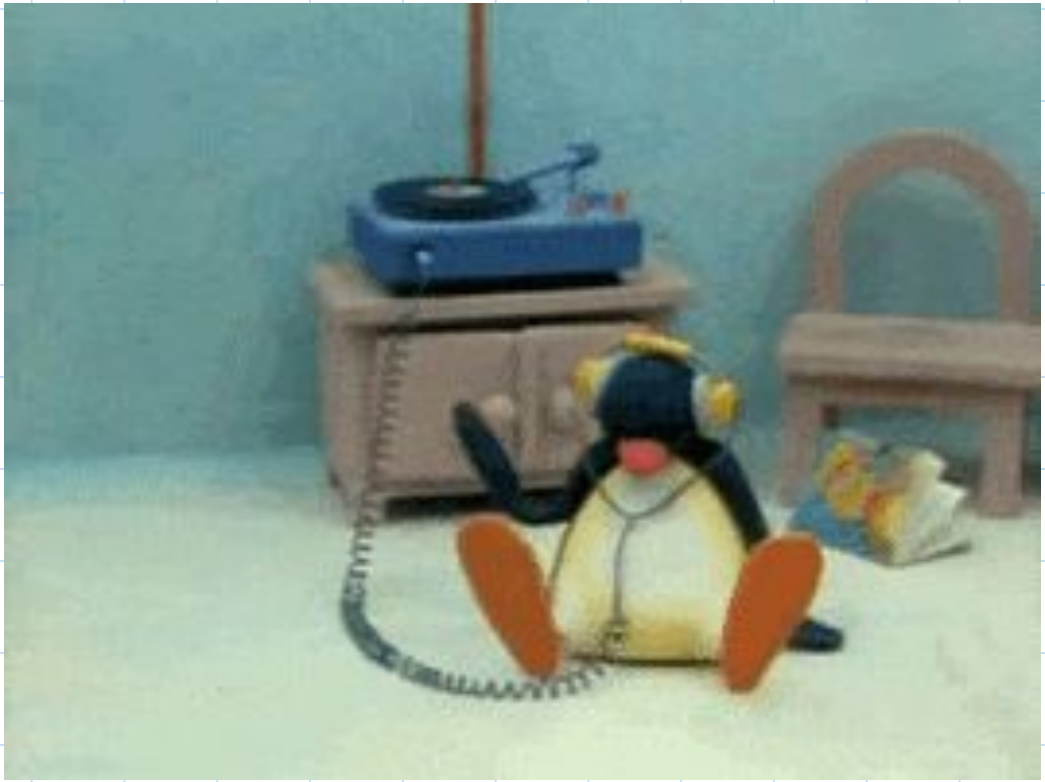

LISTEN TO READING INSTRUCTIONS

1. Listen to the Squiz Kids Podcast (https://www.squizkids.com.au/)
2. Or listen to something on the radio or TV
3. Write a summary of one thing you learned

READ TO SOMEONE

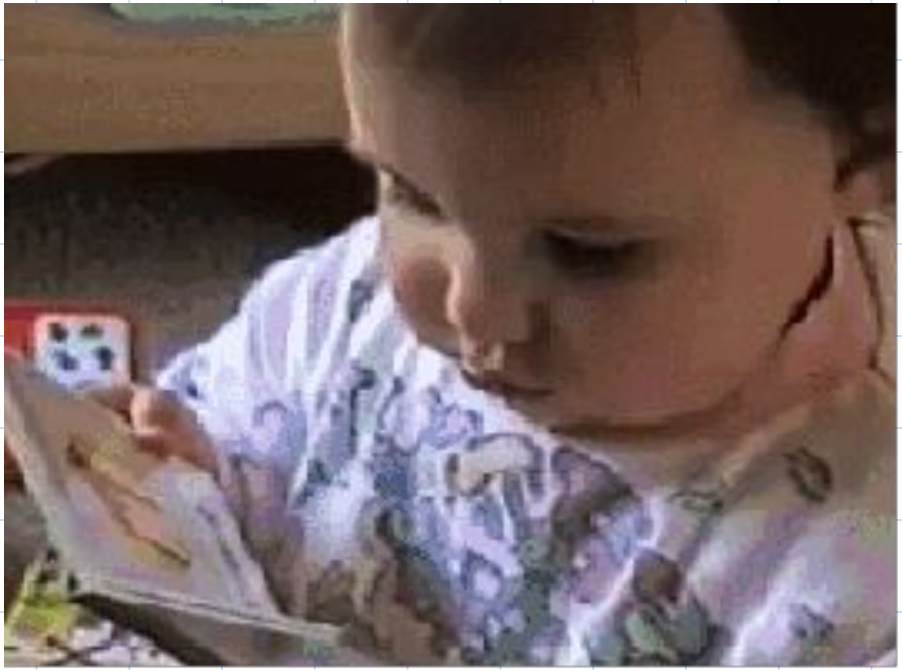

READ TO SOMEONE INSTRUCTIONS

1. Find a someone, or a something!
2. Click on the link & use the code to log in.
3. Choose a poem to read!

The School Magazine

Click Here: The School Magazine

https://theschoolmagazine.com.au/activities/c49c5753-febb-4068-b21c-28cae6ff0fa7

CLASSROOM CODE: F7N48D

BONUS SLIDE!

What do you meme?

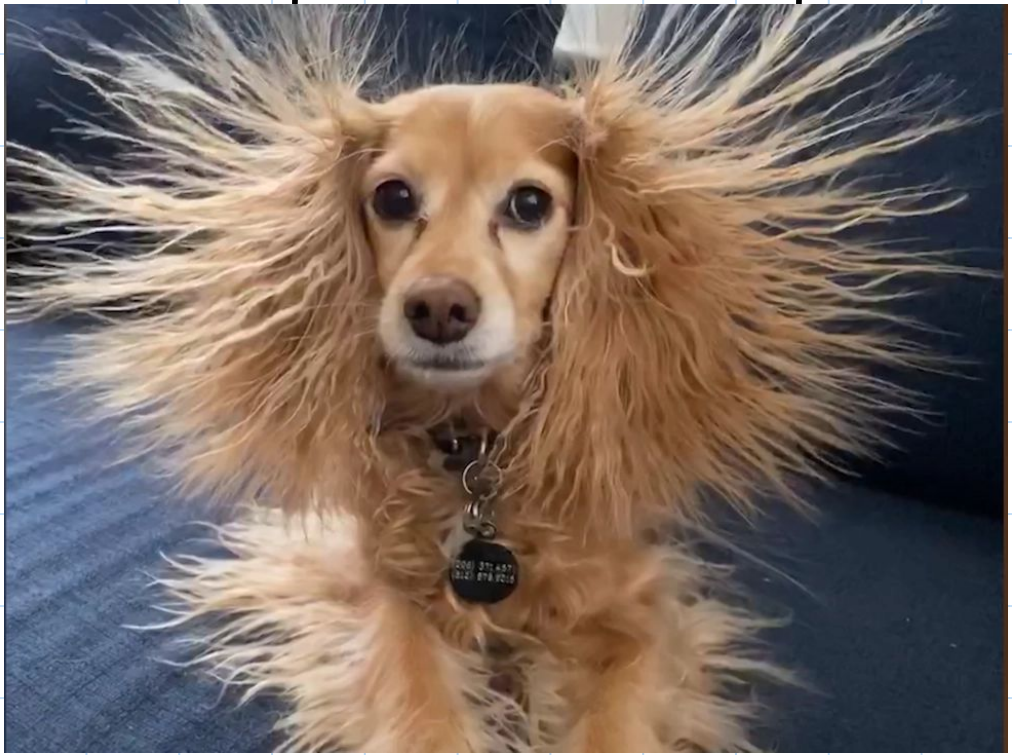

Write a caption for this photo.

MATHS

Week 3

Week 3

Addition and Subtraction and Financial Literacy

MONDAY

Lesson 1

	Yellow	Green	Blue	Purple
Learning Intention	We are learning to create a budget and calculate our spending.		We are learning to create a more complex budget, plan our spending and modify a savings plan.	
Success Criteria	I can spend within my budget.	I can estimate costs, plan a budget and keep to it.	I can create a savings plan and keep to a budget.	I can create a savings plan for an event, estimate costs, plan a budget and spend to it.

Vocabulary

budget

spending

finance

quantity

change

money

savings

discount

Warm-up

Yellow	Green	Blue	Purple

1. Look at the menu to calculate the total bill. Tegan bought a slice of cake, 3 pies and 2 drinks. How much change did she get from $50?

2. If you had $15.00 how would you spend it? Calculate the cost. How much change would you have?

MENU

Cake: $5.75 a slice
Pies: $6.40 each
Drinks: $2.90

Guided Activity

Yellow	Green	Blue	Purple

Go to the following link (ABC Education/Mixed Up Maths)

https://iview.abc.net.au/video/CK1511H012S00

Consider the following questions while you view the video:

How does the host plan to spend his $100? What amount is he planning to spend on each attraction?

The human cannonball was $50 but how much with a discount of 10% off?

Two lions were $80. How much with a discount of 50% off?

What do you think of his budget and how he spent his $100?

Reflection Questions:

In what ways is a budget useful?

If you had $100 to spend on gifts for your family how would you plan to spend that? Write down some suggestions for gifts with their approximate costs.

Yellow	Green	Blue	Purple

Money Problems?

Question	Working Out/ Answer
A chicken wrap costs $4.95. Avocado costs 75c extra and tomato costs 50c. How much for two chicken and tomato and avocado wraps?	
Andrea bought 1 cricket bat and 4 cricket balls. How much change did she get from $200? cricket bat: $88.00 cricket balls: $14.00 each	
The price of each pie is shown. Steak: $4.10 Chicken: $4.75 Vegetable $3.85 How much for 2 steak pies, 2 chicken pies and 1 vegetable pie?	
Sung wants to buy two new soccer balls for $39.50 each. So far he only has $53.00. How much more does he have to save?	

Yellow	Green	Blue	Purple

Grocery Time

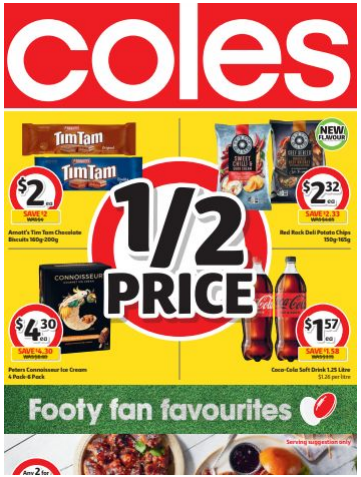

Using the Coles Catalogue PDF do the shopping for the week. Record your spending on the following slides.

Your budget is $140.00

How much money did you spend?

How much money did you save?

Item	Individual Cost $	Quantity (how many)	Total Cost $

Item	Individual Cost $	Quantity	Total Cost $

Item	Individual Cost $	Quantity	Total Cost $

Total Cost:
Total Saved?
Is this enough food to feed your family for the week?
How much do you need you would need to spend per week to feed your family?

Yellow	Green	Blue	Purple

Coles Catalogue

Using the Coles catalogue calculate the cost of the following.

Question	Working Out/ Answer
3 x Australian Kensington Pride Mangoes 1 x Nestlé Milo 700g 2 x Vege Deli Crisps 100g	
1 x Slow Hills Free Range RSPCA Approved Whole Chicken 4 x Chobani Fit X Yogurt 140g 2 x Coles Australian Free Range Eggs 12 Pack 700g	
I want beef burgers for dinner. Find and calculate the cost of the ingredients.	

Fruit & Vegetables | coles

100% Aussie Modi Apples — $3.90 kg

Australian Modi Apples

350g punnet
- Australian Premium Strawberries 350g Punnet $4.40 per kg — $4.
- Australian Blueberries 125g Punnet $16.00 per kg — $2.
- Australian Loose Sweet Corn Single and Bag $1.00 $0.89 per pcs where you buy 4 — 4 for $3.
- Organic Australian Baby Cucumbers 375g Pack $13.33 per kg — $5. Organic Vegetable
- Coles Australian Qukes Baby Cucumbers 250g Pack $14.00 per kg — $3.50
- Coles Californian Natural Walnuts 400g Pack $20.00 per kg — $8.

100% Fresh Aussie Mushrooms
Spinach & Mushroom Pizza
Click here for this recipe >

- Coles Australian White Button, Cap or Sliced Mushrooms 200g Pack $18.50 per kg — $3. Serving suggestion only

Deli & Seafood | coles

FRESHLY MADE PLATTERS FROM THE DELI
Order your platter in store at the deli counter or online
We only need 24 hours notice (72 hours for seafood) to prep your platter to leave it to us!

- Coles Snackers Delight Platter — $12.
- Coles Classic Sharing Platter — $25.

*This may vary on weekends and public holidays.

- 2kg Bag — $26. SAVE 1.7kg WAS $27.50
- 1kg Pack — $14. DOWN DOWN WAS $16 AVG WGHT
- 1kg Pack — $24. SAVE 2.7kg WAS $26.70
- 2 x 1kg Pack — $20. SAVE 2.4kg WAS $22.40
- Coles Chicken or Italian Style Salami From the Deli
- Prime Short Cut Rindless Bacon From The Deli
- Don Ibérico Premium Leg Ham From the Deli
- Hero Twiggy Sticks Assorted 200g
- Coles RSPCA Approved Hot Roast Chicken From Our Deli — $10. EVERY DAY LOW PRICE
- MSC Raw Banana Prawns Thawed From the Deli
- $26.40 kg. SAVE $3.50 WAS $29.90
- Fresh Tasmanian Salmon Skin On Portions Cut to Size. Product not smoked.

Serving suggestion only

coles

coles

1/2 PRICE

- Arnott's Tim Tam Chocolate Biscuits 200g — $2.20 SAVE 1.0 WAS $3.20
- Old El Paso Stand 'N Stuff Soft Taco Kit 340g $11.76 per 100g — $4. SAVE 1.0 WAS $5.00
- Real Rock Deli Potato Chips 175g-185g — $2.32 SAVE 1.28 WAS $3.60
- Twinings Tea Bags 100 Pack $0.06 per each — $5.60 SAVE 1.40 WAS $7.00
- Peters Connoisseur Ice Cream 4 Pack-6 Pack — $4.30 SAVE 1.70 WAS $6.00
- Coca-Cola Soft Drink 1.25 Litre $1.26 per litre — $1.57 SAVE 1.18 WAS $2.75
- Sunset Excellence Dishwashing Tablets 30 Pack or Gold 51 Pack — $15. SAVE 1.0 WAS $16.
- Zooper Dooper 25 Pack $0.08 per 100ml. — $3.10 SAVE 1.90 WAS $5.00
- Pepsi, Solo or Schweppes Soft Drink 24x375ml $1.65 per litre — $14.70 SAVE 10.85 WAS $25.55
- Huggies Ultra Dry Jumbo Nappies 66 Pack-90 Pack or Newborn or Infant Nappies Jumbo 96 Pack-108 Pack — $25. SAVE 10 WAS $35.

Footy fan favourites

Serving suggestion only

- Any 2 for $12 MIX 'N MATCH SAVE 1.9
- Coles Beef, Thyme & Parsley Burgers 500g or Beef, Onion & Tomato Burgers 500g or Honey & Soy Bug Rashers 450g Selected stores. See in-store for details.

View this week's meat specials

NSW ON SALE Wed 15 Sep to Tues 21 Sep 2021

Save time. Shop online. coles.com.au — Contactless collect — Contactless delivery

ONLINE ONLY SPECIALS
Shop online for even more savings
Lower the cost of your weekly shop with exclusive specials you can only get online.
shop now

See page 33 for terms & conditions.

1/2 PRICE

- Reed Foods Corn Thins 120g-190g — $1. SAVE 1.0 WAS $2.
- The Natural Cracker Co. Crispy Crackers 100g $1.50 per 100g — $1.75 SAVE 0.25 WAS $2.00
- Tostitos Tortilla Chips 175g $1.18 per 100g — $2.09 SAVE 0.91 WAS $3.00
- Mars Mini Bars 35g-50g, Revel Medium Bars 50g-55g or Violet Crumble Bar 50g — $1. SAVE 1.0 WAS $2.
- Violet Crumble Choc Honeycomb 170g-180g — $2.20 SAVE 1.80 WAS $4.00
- Peckish White Rice Crackers 100g $1.10 per 100g — $1.10 SAVE 1.10 WAS $2.20
- Toblerone 200g or Lindt Carnet 227g-255g — $10. SAVE 10.0 WAS $20.
- Cadbury Roses Tin Chocolate 420g $3.10 per 100g — $13.30 SAVE 12.50 WAS $26.
- Cadbury Favourites Boxed Chocolate 600g $2.33 per 100g — $14. SAVE 7.0 WAS $21.
- Coles RSPCA Approved Chicken Wings Savory & Soy 1kg from the Meat department — $12. SAVE 2.
- Coles Beef, Thyme & Parsley Burgers 500g — Any 2 for $12 MIX 'N MATCH SAVE 1.9
- Coles Beef Lobel Gourmet Cheese 100g-225g or Coles Finest Dip 170g — Any 2 for $12 SAVE 30%
- Coles Australian No Added Hormones Pork Loin Chops or Ribs or Porterhouse Steak 470g-580g — $2.50 SAVE 2.50 WAS $5.00
- Three Aussie Farmers Louisiana Style Pork Sausages 500g — $2.50 SAVE 2.50 WAS $5.00
- Arnott's Salt Crackers 225g or Crackin Grapeseed 175g — $2.50 SAVE 2.50 WAS $5.00

Footy Fan Favourites | coles

Serving suggestion only

- Schweppes Mixers, Soft Drinks or Mineral Water 1.1 Litre $1.55 per litre. On sale for 2 weeks. — 2 for $3.40 SAVE 90¢
- Tuckers Artisan Crackers 100g or Back to Basics Veggie Crackers 65g — $2.40 SAVE 50¢ WAS $3
- Heat Breeds BBQ Briquettes 4kg $5.26 per kg. On sale for 2 weeks. — 1/2 PRICE $4.97 SAVE 14.98 WAS $9.95
- Herbert Adams Slow Cooked Chunky Beef Pies 600g $7.50 per 100g — $6. SAVE 1.50 WAS $7.50
- McCain Frozen Pizza Slices 6 Pack 600g $8.92 per 100g — $5.50 SAVE 1.50 WAS $7
- Bundaberg Brewed Drink 4x375ml. $2.00 per litre — 2 for $9 SAVE $3.70

coles

FOOTY FAVES

Exclusive products to fuel the footy fan
Coles Footy Faves are real crowd pleasers. A whole bunch of delicious, easy meal solutions and snacks, all made with no artificial colours or flavours. Discover the entire range in store and online, you can't miss the distinctive AFL and AFLW packs.

Proud partner of the AFL and AFLW

- Coles Footy Faves Hamburger Buns 4 Pack 200g $1.35 per 100g — $2.70 EVERY DAY LOW PRICE
- Coles Footy Faves Beef Sausages with Garlic & Herb 1kg $8.00 per kg — $8.
- Coles Footy Faves Stone Ground Tortilla Chips 400g $1.00 per 100g — $4. EVERY DAY LOW PRICE
- Coles Footy Faves Hot Dog Rolls 6 Pack $0.42 per roll — $2.50 EVERY DAY LOW PRICE
- Coles Footy Faves Chicken Wire Balls 720g $1.39 per 100g — $10.
- Coles Footy Faves Australian Navel Oranges 2kg Bag $1.63 per kg — $4.90 SAVE 2.10
- Coles Kitchen Footy Faves Australian BBQ Veggie Medley 600g Pack $0.90 per kg — $4.
- Coles Kitchen Footy Faves Burger Slow Salad Kit 350g Pack $1.14 per kg — $5.

Meat | coles

Serving suggestion only

- Coles Australian Lamb Boneless Shoulder Roast — $17. SAVE 2.0 WAS $19.
- Coles Australian Lamb Cutlets Product will smoke — $34 kg. SAVE $8 kg WAS $42
- Coles Australian Free Range Pork Leg Roast Boneless Zero waste cook — $10. SAVE 2.0 WAS $12.
- Coles Made Easy Chicken Strips in Sweetish Seasoning 500g $8.98 per kg — $9. SAVE 1.0 WAS $10.
- Slow Hills Free Range RSPCA Approved Whole Chicken From the Meat department — $7.90 SAVE 1.10 WAS $9.
- British Sausages Co Pork Cumberland Sausages Bag 600g $14.00 per kg — $6.50 SAVE 1.50 WAS $8.
- Coles Australian No Added Hormones Slow Cook Beef Brisket Product will smoke — $14 kg. SAVE $2 kg WAS $16

coles | Fruit & Vegetables

100% Aussie Kensington Mangoes
New season
Aussie Farms First

$3.50 ea

Australian Kensington Pride Mangoes

Fresh SPECIALS

To find even more great Fresh Specials Click here

Drinks & Snacks | coles

1/2 PRICE

- Smith's Crinkle Cut Potato Chips or Doritos Corn Chips Party Size 300g or Red Rock Deli Potato Chips Party Size 290g — $3.50 SAVE 3.50 WAS $7.
- Ritz Cracker Bites Crackers 180g $1.11 per 100g — $2. SAVE 1.0 WAS $3.
- Monster Energy Drink 4x500mL $2.00 per litre — $7.60 SAVE 9.40 WAS $17.
- Chemists Choice Snacks 125g $1.60 per 100g — $2. SAVE 0.60 WAS $3.
- Coca-Cola, Fanta or Sprite Soft Drink or Mount Franklin Sparkling Water 10x375mL $2.11 per litre — $7.90 SAVE 6.30 WAS $14.
- Gatorade Sports Drink 600mL $3.58 per litre — $2.15 SAVE 1.35 WAS $3.50
- Haribo Bag 140g-150g — $1.50 SAVE 2.50 WAS $4.
- Red Bull Energy Drink 4x250mL $7.00 per litre — $7. SAVE 1.0 WAS $8.
- Burger Rings, Twisties or Cheetos Party Bag 145g-270g — $3. DOWN DOWN WAS $4 MAY 2018
- Mars Large BBAR's, Maltesers, Pods or Skittles 280g-380g — $6. DOWN DOWN WAS $8.50 MAY 2018

coles | Easy Lunches at Home

Serving suggestion only

- Coles Kitchen Classic Coleslaw, Pasta or Potato Salad 250g Pack $0.60 per kg — $5. Any 2 for $5 MIX 'N MATCH SAVE 1
- Coles Kitchen Pizza 470g $1.06 per 100g — $5. EVERY DAY LOW PRICE
- OB Finest Crackers 190g $4.00 per 100g. From the Deli — $6. EVERY DAY LOW PRICE
- 1/2 PRICE Don Skinless Footy Franks 375g $8.00 per kg. From the Dairy department. On sale for 2 weeks — $3. SAVE 3.
- Black Swan Classic Dip 200g $1.50 per 100g. *See page 23 for T&Cs — $6. Any 2 for $6 MIX 'N MATCH SAVE 1
- Costellio Blue or Double Cream Brie 150g $36.00 per kg — $5.40 SAVE 2.70

Pantry | coles

1/2 PRICE

- Mahnaqui's Choice Basmati Rice 1kg $3.99 per 800g — $9.50 ea — SAVE $4.50 WAS $13.99
- Salmin Noodles Cup 70g $5.63 per 80kg — 75¢ ea — SAVE 75¢ WAS $1.50
- Plumrose Leg Ham 340g $11.25 per 1kg — $3.95 ea — SAVE $3.95 WAS $7.90
- Ayam Hawker Market 200g $6.25 per 100g — $1.75 ea — SAVE $1.75 WAS $3.50
- Bonne Maman Conserve 370g $3.00 per 100g — $1.75 ea — SAVE $1.25 WAS $3.00
- Nestlé Sweetened Condensed Milk 395g $0.73 per 100g — $1.25 ea — SAVE $1.25 WAS $2.50
- Heinz Beans 595g or Spaghetti 535g — $2. ea — SAVE $0.90 WAS $2.90
- Indomie Mi Goreng Fried Instant Noodles 85g $1.17 per 100g — 50¢ ea — SAVE 67¢ WAS $1.67
- Coles Garlic Aioli 250g, Pickle Twice 320g, Red Pesto Mayonnaise 300g or Pesto Twice 240g — $2.25 ea — EVERY DAY LOW PRICE
- Coles Asia Egg Noodles 340g $0.70 per 100g — $2. ea — EVERY DAY LOW PRICE

5 BONUS Picnicware credits*

for new members who register to Flybuys by 12 October 2021

FREE WITH 15 CREDITS — Set of 2 bowls 15cm
FREE WITH 20 CREDITS — Serving bowl 18cm
FREE WITH 15 CREDITS — Set of 4 plates 24cm
FREE WITH 15 CREDITS — Set of 2 dipping bowls 10cm
FREE WITH 15 CREDITS — Serving bowl 23cm

Flybuys — Register via the Flybuys app or flybuys.com.au — Find out more

*Offer available while stocks last or for a limited time. Terms apply. Per Flybuys & Coreflood terms and conditions, you must be a Flybuys member and be at least 18 years of age to participate in this offer. Flybuys points are earned on eligible purchases at participating stores. Flybuys points are not earned on fuel, gift cards, tobacco, alcohol, lottery, lottery tickets, prepaid Flybuys products, Business Rewards and Flybuys Account. Bonus credits will follow up to two weeks to be credited, after completing qualification. Standard Flybuys terms & conditions apply.

Fridge | coles

Serving suggestion only

Aussie, sow stall free bacon and ham for easy, delicious lunches

- Coles Australian Made Rindless Short Cut Bacon 200g — $4.50 pk — SAVE $1.50 WAS $6.00 — $22.50 per kg — Coles Australian Made
- Coles Australian Made Double Smoked Leg Ham 200g — $5.50 pk — SAVE $1.50 WAS $7.00 — $27.50 per kg — Coles Australian Made

coles | Snacks

- Lindt Excellence or Lindor Block Chocolate 80g-100g Excludes Lindt Excellence Plus. 70% Range. 2nd week on sale — $3. ea — SAVE $1.00 WAS $4.00
- Cadbury or Europe Blocks or 110g-135g — $3. ea — SAVE $1.00 WAS $4.00
- Cadbury Family, Marvellous Creations or Bubbly Block Chocolate 165g-190g — $3.50 ea — SAVE $1.50 WAS $5.00
- Eclipse Mints 44g $0.55 per 100g, 3rd week on sale — $2.40 ea — SAVE $0.67 WAS $3.07
- The Natural Confectionery Co. Family Bag 180g-360g — 2 for $5 — SAVE $3 WAS $8.00
- Lindt Lindor Bag 137g-175g or Caramel Squares 124g — $6. ea — SAVE $2.00 WAS $8.00

ONLY coles — Woman's Weekly — Allen's PARTY CAKE BOOK — FREE BOOK — WITH THE PURCHASE OF ANY 3 ALLEN'S OR NESTLE BAKERS' CHOICE PRODUCTS IN A SINGLE TRANSACTION* — Allen's Medium Bag 340g-400g Grande Bag Jumbo — $2. ea — SAVE 1.70 WAS $3.70 — Nestlé Bakers' Choice Choc Bits Milk Value Pack 375g | 1 kg or 500g — $5.50 ea — DOWN DOWN WAS $6.00 EACH 2021 — Allen's Women's Weekly Party Cake Book — $12. ea

ADVERTISED PROMOTION — *While stocks last. Promotion is Nestlé Australia Ltd.

Snacks | coles

1/2 PRICE

- belVita Soft Bakes Biscuits 50g-200g — $2.25 ea — SAVE $2.25 WAS $4.50
- Thins Potato Chips 150g-175g — $1.75 ea — SAVE $1.25 WAS $3.00
- Premium Original 300g $0.67 per 100g — $2. ea — SAVE 1 WAS $3
- Arnott's Marie or Milk Arrowroot Biscuits 250g $0.72 per 100g — $1.80 ea — SAVE $0.80 WAS $2.60
- Arnott's Cream, Scotch Finger or Choc Ripple Biscuits 200g-250g — $2. ea — SAVE $1 WAS $3
- Mars Medium Fun size 132g-216g — $3.50 ea — SAVE $3.50 WAS $7.00
- Nestlé Fun Pack 140g-185g — $3.50 ea — SAVE $3.50 WAS $7.00
- Smith's Chips 6 Pack 78g, Jumpy's Snacks 6 Pack 96g or CC's Corn Chips 175g — 2 for $5 — SAVE $1.28

FREE Picnicware — Free Picnicware credits terms and conditions — Spend $20 in one transaction of Coles or Coles Online (after savings and discounts but before any Flybuys or Coles Rewards redemption) and receive a Bonus Credit when you also purchase a participating product from a participating brand. Limit of one Bonus Credit per transaction. Excludes pre-loaded, prepaid or open gift cards, liquor, smoking/tobacco products, mobile phones and mobile phone plans, recharge, Opal top-up, calling cards, eBay and Marketplace purchases, Back-Up Care, Coles Express. Offer available while stocks last only. Earn credits until 12 October 2021. For full terms & conditions visit www.coles.com.au/picnicwaresterms

coles | Drinks

1/2 PRICE

- Coca-Cola Soft Drink 30x375mL $0.82 per litre — $22.25 ea — 28% OFF
- G Active Electrolyte Water 600mL $2.92 per litre — $1.75 ea — SAVE $0.25 WAS $2.00
- Golden Circle Tetra Drink 6x250mL $2.80 per litre. Excludes Pineapple — $2.70 ea — SAVE $0.30 WAS $3.00
- Golden Circle Tetra Drink 6x250mL $2.80 per litre. Excludes Pineapple — 2 for $7.80 — SAVE $1.20
- Frantelle Natural Spring Water 24x600mL $0.63 per litre — $9. ea — SAVE $2.40 WAS $11.40
- Shine Neurotropic Energy Drink 6x250mL $7.96 per litre — $7.95 ea — SAVE $1 WAS $8.95
- Raw C Natural Pure Coconut Water 1 Litre $3.00 per litre. On sale for 2 weeks — $3. ea — SAVE $0.50 WAS $3.50
- Coles Mineral Water 1.25 Litre $0.80 per litre — $1. ea — EVERY DAY LOW PRICE
- V Energy Drink Can 250mL $9.60 per litre — $2.40 ea — DOWN DOWN WAS $2.80 EAT 2021
- Diet Rite Cordial 1 Litre $0.100 per litre — $3. ea — DOWN DOWN WAS $3.50 EAT 2021

Pantry | coles

1/2 PRICE

- Vitasoy Almond Milk 1 Litre $4.35 per litre — $1.35 ea — SAVE $3
- Vege Deli Crisps 180g $2.75 per 100g — $2.75 ea — SAVE $1.50 WAS $4.25
- Uncle Tobys Lo Sneak Value Pack 264g $2.08 per 100g — $5.50 ea — SAVE $2.50 WAS $8.00
- Nestlé Sweetened Condensed Milk 395g $0.73 per 100g — $2. ea — SAVE $1.25 WAS $3.25
- Greenback Plant Protein Bar 50g $5.00 per 100g, 2nd week on sale — $2.50 ea — SAVE $2.50 WAS $7.50
- Vego Peanut Butter 470g $1.60 per 100g — $4.70 ea — SAVE $2.30 WAS $7.00
- Bonne Maman Conserve 370g $1.00 per 100g — $4. ea — SAVE $1.25 WAS $5.25
- Nutella Hazelnut Spread 750g $1.60 per 100g — $6. ea — SAVE $2.50 WAS $8.50
- Wellness Road Toasted Almond 550g $0.90 per 100g — $5. ea — SAVE $2.50 WAS $7.50

EVERY DAY LOW PRICE

- Coles Perform Plant or Whey Protein Bar 40g $1.00 per 100g, *any pack 12 or 15pk — $2. ea — BONUS Flybuys
- Wellness Road Toasted Almond 550g $0.90 per 100g — $5. ea — NEW

coles | Pantry

- Organics Organic Indian Simmer Sauce 500g $0.50 per 100g — $2.50 ea — SAVE $2.50 WAS $5.00
- Colavita Estate Extra Virgin Olive Oil 375mL $2.00 per 100mL — $7.50 ea — SAVE $2.50 WAS $9.50
- Campbell's Stock Pots 500mL $1.12 per 100mL — $5.60 ea — SAVE $1.40 WAS $7.00
- Annalisa Beans 400g $2.50 per kg — $1. ea — SAVE $1.50 WAS $2.50
- Martin's Kitchen Meal Kit 342g-419g — $5. ea — SAVE $2.50 WAS $7.50
- Lean Kitchen Soy 270g-275g — $4. ea — SAVE $1.50 WAS $5.50

ONLY coles — UNCLE TOBYS — Goodness Bowl — BONUS Flybuys* — *Two page 23 for T&Cs

- Uncle Tobys Goodness Bowl Muesli Almonds, Cashews & Cinnamon 375g $5.33 per 100g — $8. ea — DOWN DOWN WAS $9.50 EAT 2021
- Uncle Tobys Goodness Bowl Tasty Flakes Berry 415g $1.20 per 100g — $5. ea — SAVE $1.50 WAS $6.50
- Uncle Tobys Goodness Bowl Muesli Sultana, Currants & Almonds 415g $1.17 per 100g — $4.80 ea — SAVE $1.70 WAS $6.50
- Uncle Tobys Goodness Bowl Muesli Sultana, Currants & Almonds 415g $1.17 per 100g — $4.80 ea — SAVE $1.70 WAS $6.50

A FLYBUYS* PROMOTION — Fill your morning with tasty goodness

Fridge | coles

- Coles Kitchen Garlic Baguette Twin Pack 400g $0.75 per 100g — $2.50 ea — DOWN DOWN WAS $3.00 EAT 2021
- Primo Bacon Pack 200g-250g From the Dairy department. *See page 23 for T&Cs — Any 2 for $9 — MIX 'N SAVE — SAVE $2 — Primo MIDDLE SLICE — Primo SHORT CUT SHREDDED BACON
- Dee Ready To Eat Kalamata Mini 100g $0.50 per kg. From the Dairy department — $4. ea — SAVE $1 WAS $5
- Tassal Sliced Smoked Salmon 250g $48.00 per kg. From the Dairy department — $12. ea — SAVE $12.20 WAS $24.20
- Atania Filled Pasta 225g $2.16 per 100g — $5. ea — SAVE $2.50 WAS $7.50
- Coles Kitchen Spinach & Ricotta Cannelloni 500g $1.00 per 100g — $6.50 ea — EVERY DAY LOW PRICE
- Coles Kitchen Butternut Pot Pies Mixed 320g-400g — $7.50 ea — EVERY DAY LOW PRICE
- Vego Delights Soy Sausages 300g $2.00 per 100g — $6. ea — DOWN DOWN WAS $8.50 EAT 2021
- Coles Natural Kitchen Flan Tofu 360g $1.75 per 100g — $2.30 ea — DOWN DOWN WAS $3.00 EAT 2021
- Probiotic Double Brie or Camembert 200g $18.00 per kg — $6. ea — DOWN DOWN WAS $8.00 EAT 2021

coles | Bakery

- Coles Bakery Rolls 6 Pack or Loaf 680g Excludes High Fibre Loaf & varieties. Selected stores only — Any 2 for $3.50 — SAVE 50¢
- Simon's Bakery Fat Free Wraps 6 Pack 270g-275g — $4. ea — SAVE $1 WAS $5
- Hedgehog Wraps 230g-300g — $4. ea — SAVE $1 WAS $5
- Mr Kipling Cakes 150g-165g — $2.40 ea — SAVE $1.60 WAS $4
- Coles Bakery Pizza Roll 2 Pack $1.20 per each. Selected stores only — $2.50 ea — SAVE $2.50 WAS $5
- Coles Bakery Iced Donuts 6 Pack $0.42 per each. Selected stores only — $2.50 ea — SAVE $2.50 WAS $5
- Coles Bakery Dirty Cakes Pink or Chocolate 1.2kg $1.00 per 100g. Selected stores only — $25. ea — EVERY DAY LOW PRICE
- Coles Bakery Rustic Baguette Selected stores only — $2.50 ea — EVERY DAY LOW PRICE

Pantry | coles

1/2 PRICE

- Le Espeshlas Olive Oil 1 Litre $0.90 per 100mL. *See page 23 for T&Cs — $9. ea — SAVE $1 WAS $10
- Wild Tides Tuna 95g $10.53 per kg — $1. ea — SAVE $0.50 WAS $1.50
- Cuccina Mistese Italian Pasta 500g $0.60 per 100g — $2. ea — SAVE $0.40 WAS $2.40
- Heinz Seriously Good Aioli or Mayonnaise 285ml-295ml — $6. ea — SAVE $2 WAS $8
- Sirena Tuna 185g $17.86 per kg — $3.30 ea — SAVE $0.70 WAS $4
- Sunrice 90 Second Rice Pouch 250g or Cup 240g-250g — $2. ea — SAVE $0.50 WAS $2.50
- Leggo's Pasta Sauce 490g-500g — $2. ea — SAVE $1.30 WAS $3.30
- John West Dolli Tuna 80g or Salmon Tempters 95g — $2. ea — SAVE $0.50 WAS $2.50

EVERY DAY LOW PRICE

- Coles Premium Sauce or Gravy 200mL $2.00 per 100mL — $4. ea
- Coles Real Liquid Stock 1 Litre $0.13 per 100mL — $1.90 ea

coles | Breakfast

1/2 PRICE

- Jordans Granola or Oat Clusters 500g-750g or Barnet Granola or Muesli 600g — $3.50 ea — SAVE $1.50 WAS $5.00
- Carman's Goodness & Grains Cereal Flakes 375g $0.75 per 100g — $2.80 ea — SAVE $1.20 WAS $4.00
- Kellogg's Nutri Grain 500g $1.08 per 100g — $5.40 ea — SAVE $1.35 WAS $6.75
- Carman's Porridge Sachets 320g or Bars 180g-270g Excludes Aussie Oat Bars 180g — $4.50 ea — SAVE $1.50 WAS $6.00
- Sanitarium Weet-Bix Blends Multi Grain 375g $0.78 per 100g — $4. ea — SAVE $1.50 WAS $5.50
- Uncle Tobys Rolled Oats Quick Sachets 10g Bowl 360g or Delicious Blends 320g — $4. ea — SAVE $1.50 WAS $5.50
- Vogel's Crunchy Oat Clusters 400g-450g — $4.90 ea — SAVE $2.10 WAS $7.00
- Nestlé Milo 700g $1.07 per 100g — $7.50 ea — SAVE $2.20 WAS $9.70

BONUS Picnicware credits — when you spend $80 or one transaction and scan your flybuys card

Bonus Picnicware credits terms and conditions — Spend $80 in one transaction and receive a Bonus Credit when you also purchase a participating product from a participating brand. Limit of one Bonus Credit per transaction. Excludes pre-loaded, prepaid or open gift cards, liquor, smoking/tobacco products, mobile phones and mobile phone plans, recharge, Opal top-up, calling cards, eBay and Marketplace purchases, Back-Up Care, Coles Express. Offer available while stocks last only. Earn credits until 12 October 2021. For full terms & conditions visit www.coles.com.au/picnicwaresterms

Fridge | coles

1/2 PRICE

Jalna Yoghurt 9kg $5.50 per 100g. *See page 22 for T&Cs

Chobani FIT Yogurt 140g $1.90 per 100g. SAVE 1.10 per 100g

Chobani Yogurt Pouch 140g or Tub 170g

Danone YoPRO Yoghurt 180g $1.70 per 100g

Gippsland Twist Yogurt 160g $2.50 per 100g

Activia Probiotics Yoghurt 4x125g $3.00 per 100g

Dairy Farmers Thick & Creamy Yoghurt 4x175g $3.43 per 100g. On sale for 2 weeks. *See page 22 for T&Cs

Dairy Farmers Thick & Creamy Yoghurt 4x175g $3.43 per 100g. *See page 22 for T&Cs

EVERY DAY LOW PRICE

Coles Australian Style Fetta 200g $3.00 per kg

Coles Butter Pat 500g $13 per 100g

EN-NSW-METRO-160-21-20AUG

Contactless Click&Collect | Contactless Home Delivery | coles.com.au 29

coles | Fridge

Philadelphia Sweet Chilli Pouncover 190g $4.00 per kg

Western Star Spreadable 375g $1.67 per 100g

Coles Australian Free Range Eggs 12 Pack 700g $1.43 per 100g. EVERY DAY LOW PRICE

Yum's Classic Dip 200g $1.50 per 100g

Black Swan Cutbud Dip 240g or Warming Dip 180g *See page 22 for T&Cs

Chicks Garnished Dip 250g or Red Rock Deli Dip 300g

MAINLAND BUTTERSOFT 100% PURE BUTTER

Mainland Buttersoft 375g $14 per 100g

Pure butter, spreadable

FROM THE FRIDGE

ADVERTISED PROMOTION

30

LA-NSW-METRO-160-21-20AUG

Pantry | coles

1/2 PRICE

1 KG PACK Bellissimo Coffee

Vittoria Mountain Grown Coffee Beans or Ground 1kg $18.25 per 100g. 2nd week on sale. SAVE 18.25 WHOLEBUY

Nescafé Coffee Sachets 10 Pack or Gold Sachets 6 Pack or Pouch On sale for 2 weeks. $3.15 ea. SAVE 15.75 WHOLEBUY

Robert Timms Coffee Bags 20 Pack $4.82 per each. SAVE 16.03 WHOLEBUY

Regal Low Mould Replacement Shake 700g $14.14 per 100g. On sale for 2 weeks. $19.25 ea. SAVE 19.25 WHOLEBUY

Starbucks by Nespresso Coffee Capsules 10 Pack $8.10 per each

Nescafé Blend 43 Instant Coffee 140g-400g or Gold 90g-100g

Arabella Chai 240g $2.08 per 100g

Purehorse Oat Organic Unsweetened Oat Long Life Milk 1 Litre $2.00 per litre

Buy a $2 card to help sick kids in NSW & ACT

100% OF PROCEEDS GO TO THE ACT CHILDREN'S HOSPITAL

John Hunter Children's Hospital

ADVERTISED PROMOTION

31

Fridge | coles

Mainland Extra Tasty Cheese Block 250g $4.00 per kg

Mainland On the Go Lunch Pack 110g

Lemnos Full Cream Fetta 180g $22.22 per kg

Bega Cheese Block 500g $14.00 per kg

Jalna Extra Tasty Cheese Slices 500g $13.10 per kg

Cracker Barrel Cheese Block or Slices 200g $20.00 per kg

BRING A LITTLE LUNCH TIME CHEER

Cheer Tasty Cheese Slices 200g $18.40 per kg. 2nd week on sale

ADVERTISED PROMOTION

28

Health, Beauty & Baby | coles

1/2 PRICE

Libra Ultra Thin Regular Pads with Wings 16 Pack $4.19 per each

Libra Tampons 16 Pack $11 per each

Vaseline Intensive Care Deep Restore Lotion 750mL $8.67 per 100mL

Latest Coles Health & Beauty Catalogue Available! Find out more

Sutsa Kids Multi or Immune Health Tablets 60 Pack* $20.83 per 100 each. *See page 22 for T&Cs

Nestlé NAN Optipro Toddler Stage 3 Formula 800g $7.88 per 100g

40% OFF ON NON & ADVANCED NAN! Excludes clearance items

Johnson & Johnson Baby Bath Bedtime 500mL $5.4 per 100mL

Huggies Baby Wipes 2x55 Pack $5.95 per 100 each

Vaseline Intensive Care Deep Restore Lotion 750mL

Johnson & Johnson Baby Bath Bedtime 500mL

Huggies Baby Wipes 2x55 Pack

Vaseline Intensive Care Deep Restore Lotion 750mL

Vaseline Intensive Care Deep Restore Lotion 750mL

Vaseline Intensive Care Deep Restore Lotion 750mL

CUB BARE

nurturing better

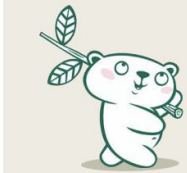

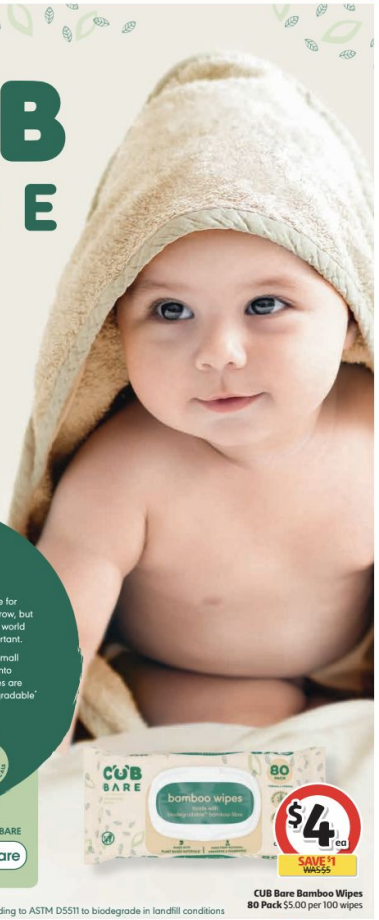

Our commitment to tomorrow.

We're here to help you protect and care for your little cub as they play, learn and grow, but we also recognise that planning for the world they will live in tomorrow is just as important.

That's why to help busy parents make small steps to care for their baby today and into the future, our range of CUB BARE wipes are made with oatmeal extract and biodegradable* bamboo fibre.

It's our pact to create real impact.

Made with plant based materials | Free of colourants and perfumes | Made from renewable, carbon cut

Click here to learn more about CUB BARE

coles.com.au/cub#bare

CUB BARE bamboo wipes 80

$4 ea SAVE $1 WAS $5

CUB Bare Bamboo Wipes 80 Pack $5.00 per 100 wipes

*Tested according to ASTM D5511 to biodegrade in landfill conditions

1/2 PRICE

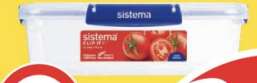

$3.75 ea SAVE $3.75 WAS $7.50

Sistema Klip It Plus Container 2.2 Litre

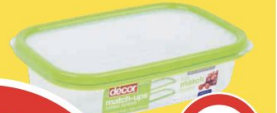

$2.75 ea SAVE $2.75 WAS $5.50

Décor Match Ups Container 800mL

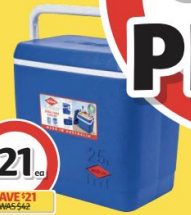

$21 ea SAVE $21 WAS $42

Willow Cooler 25 Litre

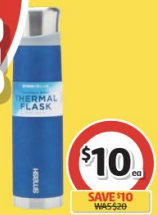

$10 ea SAVE $10 WAS $20

Smash Blue Stainless Steel Thermal Flask 550mL

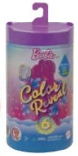

$12.80 ea SAVE $3.20 WAS $16

Barbie Chelsea Colour Reveal
Assorted characters available

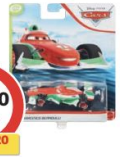

$8.80 ea SAVE $2.20 WAS $11

Cars Character Car
Assorted characters available

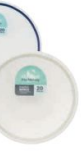

Any 2 for $6 MIX 'N SAVE SAVE $2

Straten Dinner Plates or Bowls 20 Pack $0.15 per each

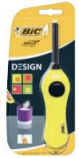

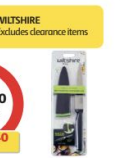

$5.60 ea SAVE $2.40 WAS $8

Bic Mega Lighter
$5.60 per each

30% OFF WILTSHIRE Excludes clearance items

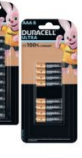

$12.60 ea SAVE $5.40 WAS $18

Wiltshire Staysharp Utility Knife

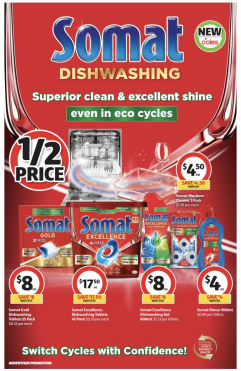

$12.25 ea SAVE $5.25 WAS $17.50

Duracell Ultra Batteries AA 10 Pack or AAA 8 Pack

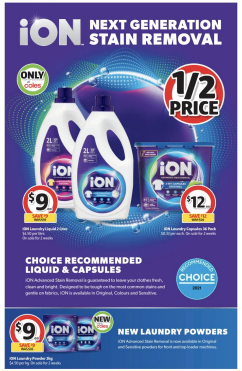

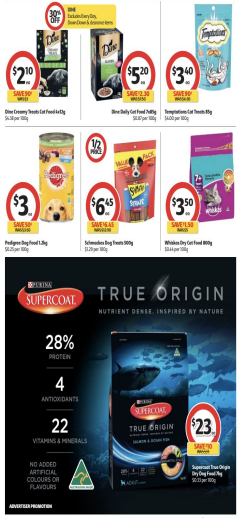

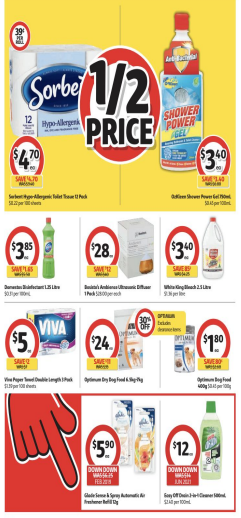

Week 3

Addition and Subtraction and Financial Literacy

Tuesday

Lesson 2

	Yellow	Green	Blue	Purple
Learning Intention	We are learning about the history of money, to understand the meaning of money words and to describe what can be done with money			
Success Criteria	I can spend within my budget.	I can estimate costs, plan a budget and keep to it.	I can create a savings plan and keep to a budget.	I can create a savings plan for an event, estimate costs, plan a budget and spend to it.

Yellow	Green	Blue	Purple

What is Money?

Money and Finance

History of Money

Today we take money for granted. We use coins, bills, checks, and credit cards without giving them a second thought. We depend on our money to hold its value and to buy things for us when we need them.

The history of money spans thousands of years from bartering and the first coins to credit cards and electronic money.

Bartering

The oldest way of doing business did not involve any money at all. People would trade goods. For example, if a person wanted a chicken, they would offer another good, perhaps a dozen apples in exchange. Once both parties agreed, they would make the trade. This form of trading was difficult and inefficient, however.

Early Money

As advanced civilizations developed, people around the world began to use money. Different regions used different types of items as money including cowry shells, salt, cattle, beads, grains, and durable metals. Over time, many societies began to use metals such as gold and silver for money. Metals were durable and could be weighed to verify their value.

The First Coins

Between 600 and 700 BC, larger cities and civilizations began to use coins made from medal. Early coins were made of all sizes and shapes. Some coins had holes in the center so they could be carried on a string. Eventually, coins were minted by the local ruler or king. These coins were more precisely made and had a stamp on them saying that they were backed by the king. These coins allowed for easier commerce as they didn't have to be constantly weighed.

The First Paper Money

Paper money was first invented around 600 AD in China. However, it wasn't commonly used as money in China until around 1000 AD. It took a lot longer before paper money was first used in Europe. Banks began to issue banknotes in the 1600s in Europe. At first a banknote was really just a promise that the bank would give the bearer a certain amount of coins. Eventually the banknotes began to be used as money.

First U.S. Money

The first U.S. paper money was Continental Currency which was printed to help finance the Revolutionary War. After the war, the Continental became worthless and coins continued to be the main form of money. During the Civil War, coins became scarce and the government began to print paper money again. This money was printed with green ink on one side and became known as greenbacks. At first, people still didn't like using paper money, but then the government said they would back the money with gold and paper money became more commonly used.

Credit Cards

Credit cards were first issued in the 1950s and 1960s. In 1958, Bank of America issued a card that would later become Visa. A number of other banks launched a rival card, MasterCard, in 1966. Credit cards have since become one of the most common forms of payment.

Interesting Facts About the History of Money

- The term "credit card" was first used in the 1888 science fiction novel *Looking Backward*.
- The first minted coins are thought to have been made in Ancient Turkey in the Kingdom of Lydia around 600 BC.
- Some early Chinese paper money is said to have had the warning "all counterfeiters will be decapitated" printed on it.
- In Ancient Japan wealth was measured using the koku, which was a unit of rice equal to what one man would eat in a year.

History of Money

Yellow	Green	Blue	Purple

1.	Before notes and coins, if you wanted a banana you might have to swap an apple for it. What is this system of swapping things called?	
2.	Before notes and coins, if you had potatoes and wanted flour, how could you get flour if the person with it didn't want or need potatoes?	
3.	Using notes and coins of today, how much money do I have if I have four $10 notes, one $5 note and three 20c coins?	
4.	Today if you want to buy something, are notes and coins the only way you can pay for things?	

Money Matching Words

Yellow	Green	Blue	Purple

Definition	Word
A plan you make to keep track of how much money you spend and where you spend it	
Money that you don't spend right away, but instead keep for later	
Payments that go to the government to pay for essential services like schools, roads and hospitals	
The place where your money is kept	
Money that you owe to someone and that you need to be pay back	
Something you spend money on that you believe will make you more money in the future	

Word Bank: bank, investment, debt, savings, budget, tax

Yellow	Green	Blue	Purple

Money Problems?

Question	Working Out/ Answer
Shane saved $97.40 for a computer game. If the game costs $179. 90, how much more does she have to save?	
Santos bought 2 kg of apples at $5.75 a kg, 2 kg of oranges at $3.75 a kg and 1 watermelon which was $5.95. How much did Santos spend?	
Look at the menu to calculate the total bill. Tegan bought a slice of cake, 3 pies and 2 drinks. How much change did she get from $50? Cake: $5.75 a slice Pies: $6.40 each Drinks: $2.90	

Yellow	Green	Blue	Purple

Money Problems?

Question	Working Out/ Answer
Firewood cost $15.70 a bag. How much did it cost Gwen for 2 bags of firewood and 1 box of fire starters at $11.65 a box?	
A plain T-shirt costs $9.30. A patterned T-shirt costs an extra $2.60. How much for two plain and 3 patterned T-shirts?	
Kyong will pay $970 for a plane fare, $995 for accommodation and $320 for meals. She has saved $1,900 already. How much more does she have to save for her holiday?	

Yellow	Green	Blue	Purple

Party Time

It's your birthday. Time to plan a party. A party will cost you money. Here you'll find out how much. Click the link to access the digital activity.

https://static.moneysmart.gov.au/teaching/resources/party-time/index.html

Imagine that for your next birthday most of your friends and family give you money instead of presents. And in total you get $50! This is a lot of money, but what will you do with it?

Item:	Price
Shirt	$24.50
Horse Riding Lesson	$40.00
XBox Game	$49.95
Movie Ticket	$9.90
Basketball	$25.00
Hat	$19.95
Roller Skates	$50.00

Using the list on the previous page, write your answer to the questions below in the space provided

Question:	Answer:
What would you buy with your birthday money?	
How much money do you need to buy what you want from the list?	
How much money do you need to buy everything on the list?	
How much does a shirt, movie ticket and basketball cost in total?	
If you bought an Xbox game, how much of your birthday money would you have left over?	
If you get $30 for your next birthday, will you save any of it? If yes, how much?	

Thursday

Activity 1 Instructions

Fill in the coordinate pairs for each picture.
Example: (1, -3)

Tip: Remember to write the x-coordinate first!

CLICK THE BOXES TO TYPE!

Type the coordinate pairs for each item.

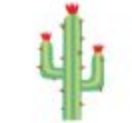

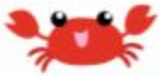

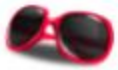

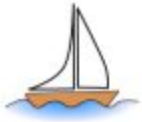

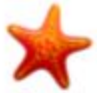

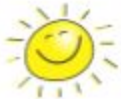

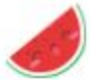

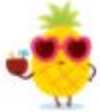

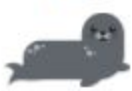

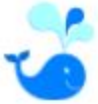

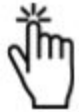

Click the box to type!

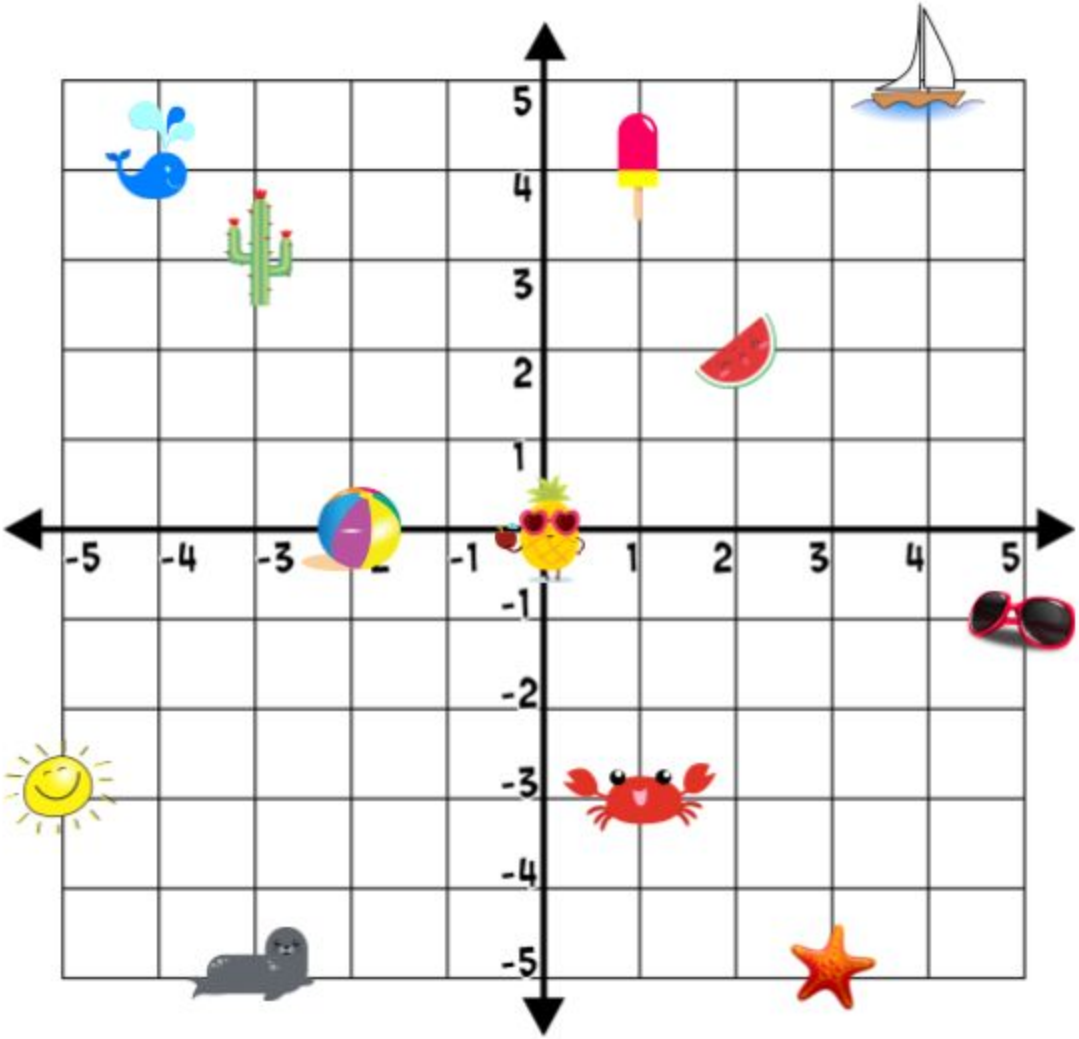

Activity 2 Instructions

Drag and drop the image to the correct location on the coordinate grid!

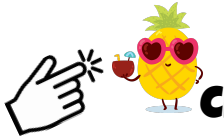

<u>Example:</u> Drag the pineapple to (1, -3)

CLICK AND DRAG!

Drag and drop each image to the correct spot!

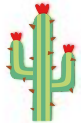

(1, 1)

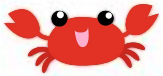

(2, -3)

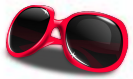

(-2, 1)

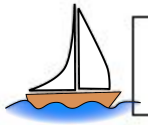

(-4, -3)

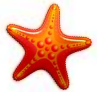

(4, 0)

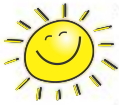

(0, 0)

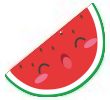

(-4, 3)

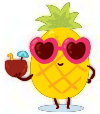

(0, -5)

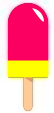

(-3, 5)

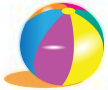

(2, 4)

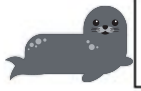

(4, -5)

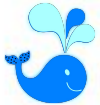

(5, 5)

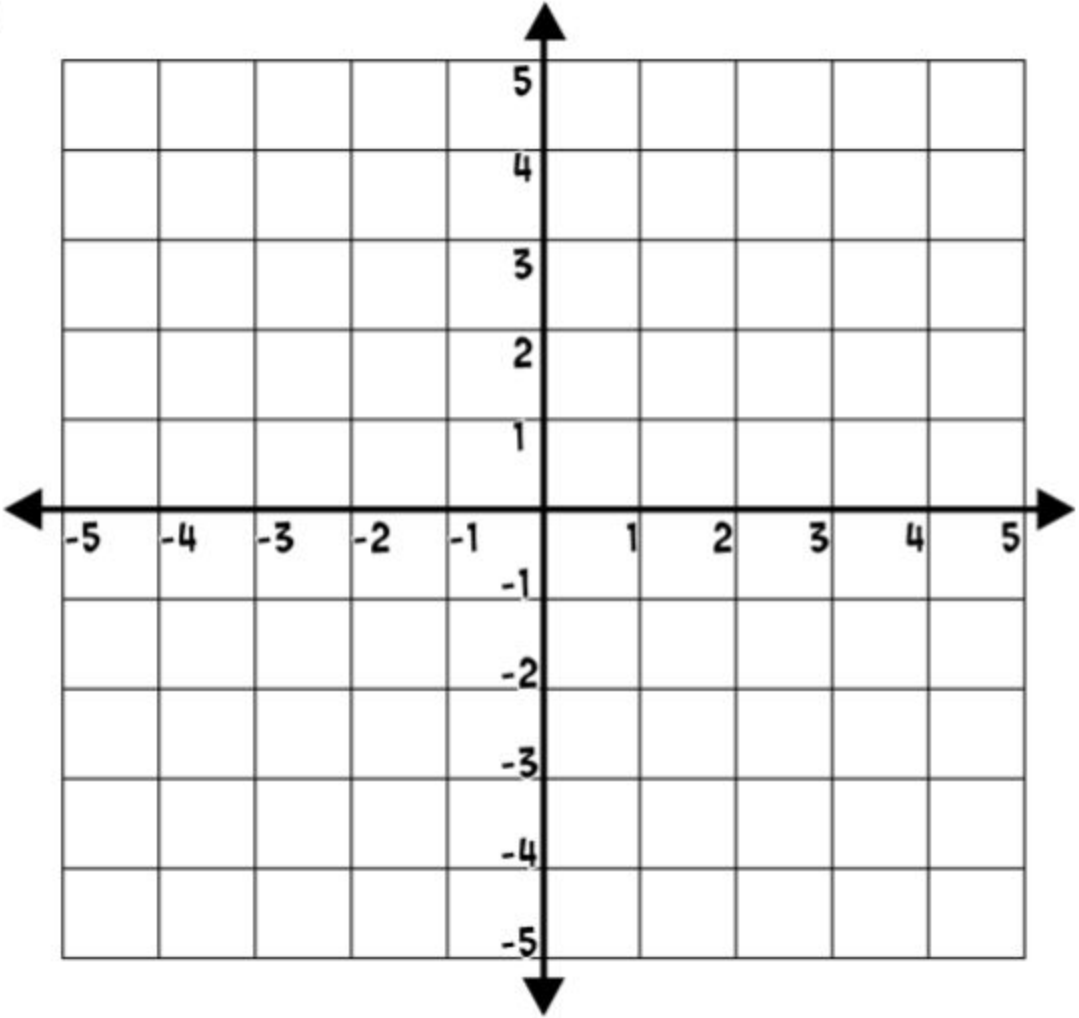

Where Does Everyone Live?

- Ocean
- Beach
- Forest
- Big City!
- Mountain Range

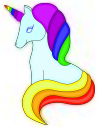

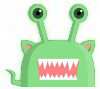

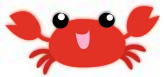

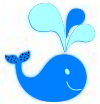

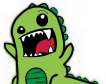

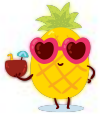

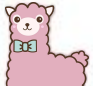

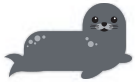

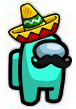

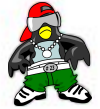

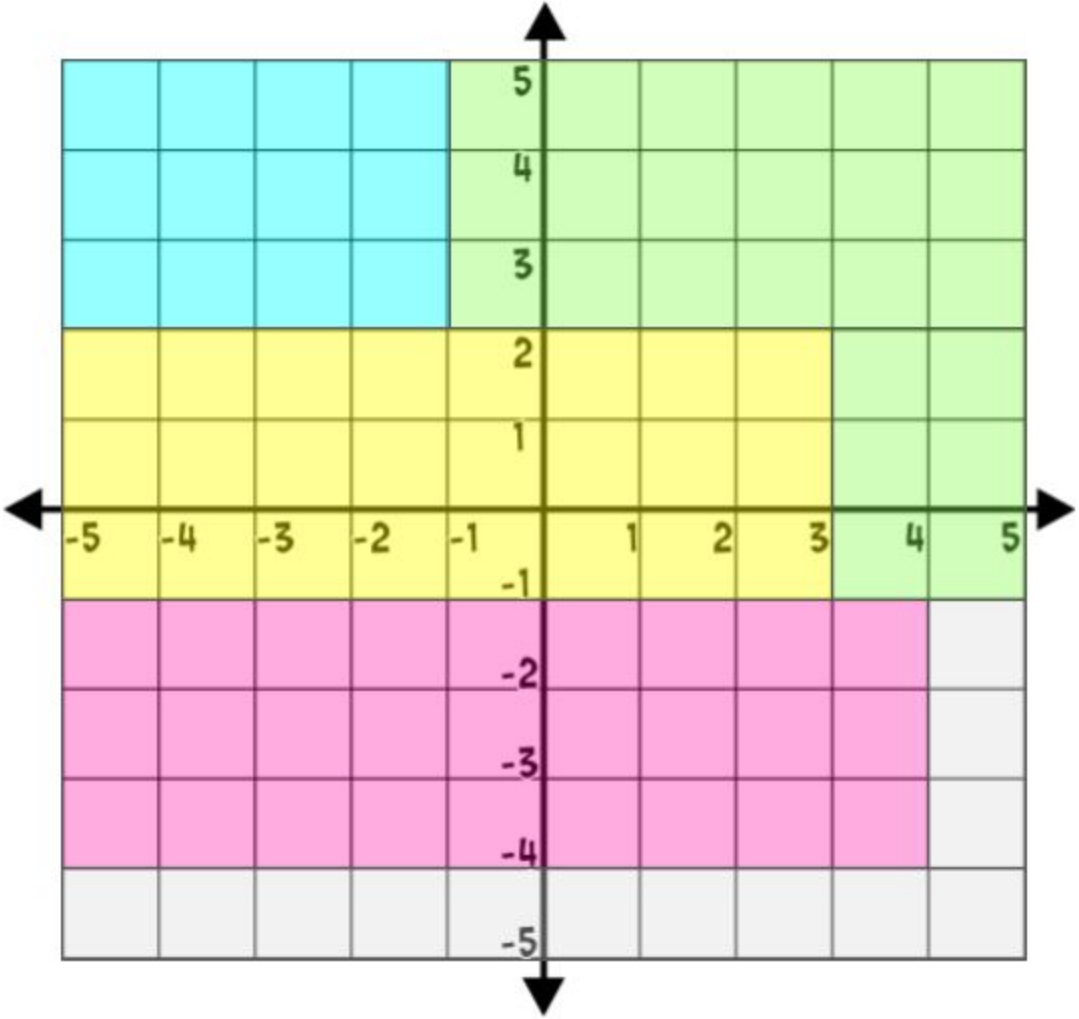

Choose a location and plot each character on the grid. Then, type your coordinates in the boxes!

Activity 3 Instructions

Type the letter that corresponds to each ordered pair to solve the riddles!

1.

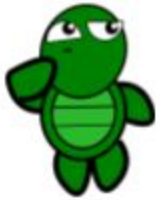

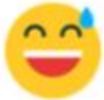

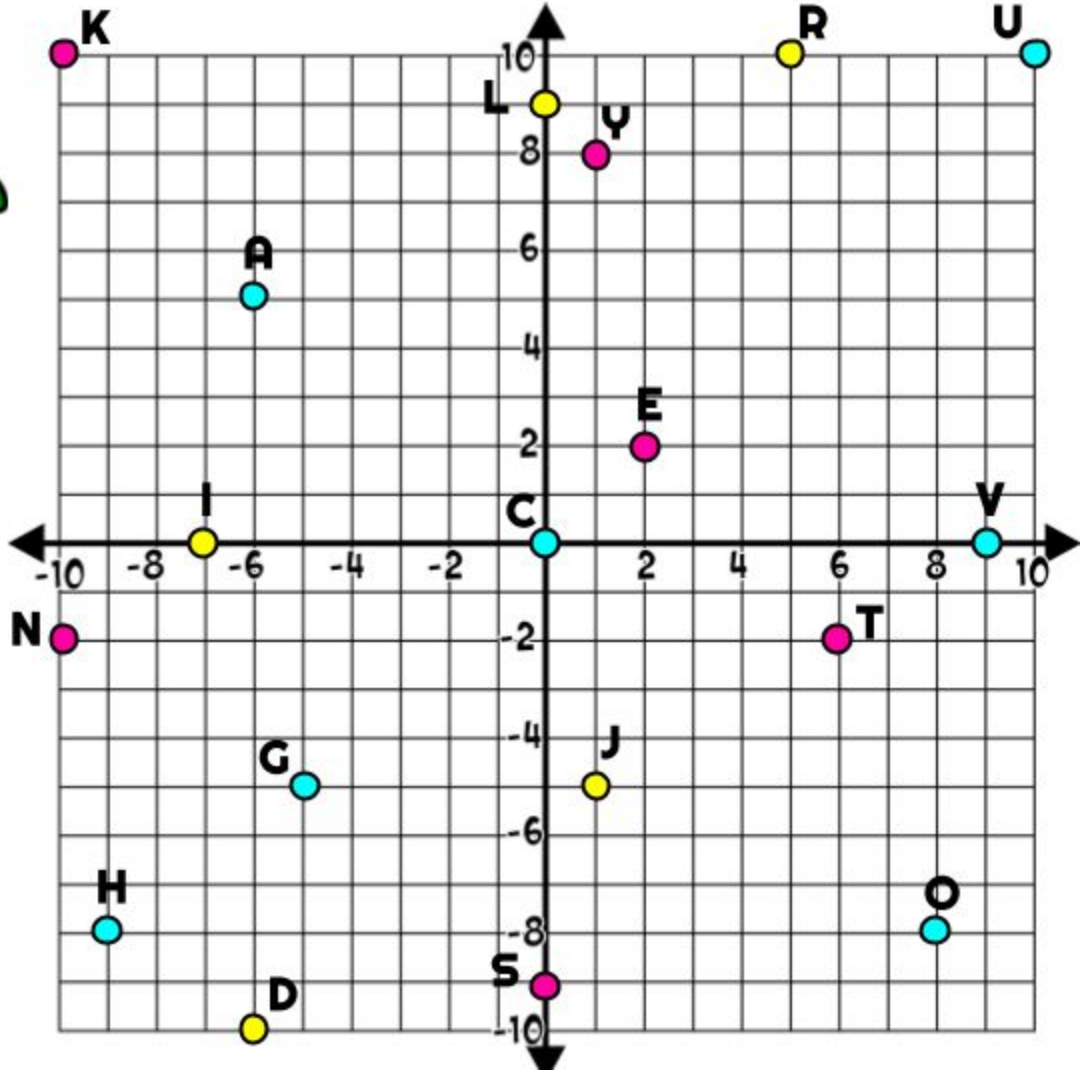

WHAT LIVES IN WINTER, DIES IN SUMMER, AND GROWS WITH ITS ROOTS UPWARD?

Type the letter that you find at each set of coordinates!

(-6, 5)	(-10, -2)

(-7, 0)	(0, 0)	(-7, 0)	(0, 0)	(0, 9)	(2, 2)

2.

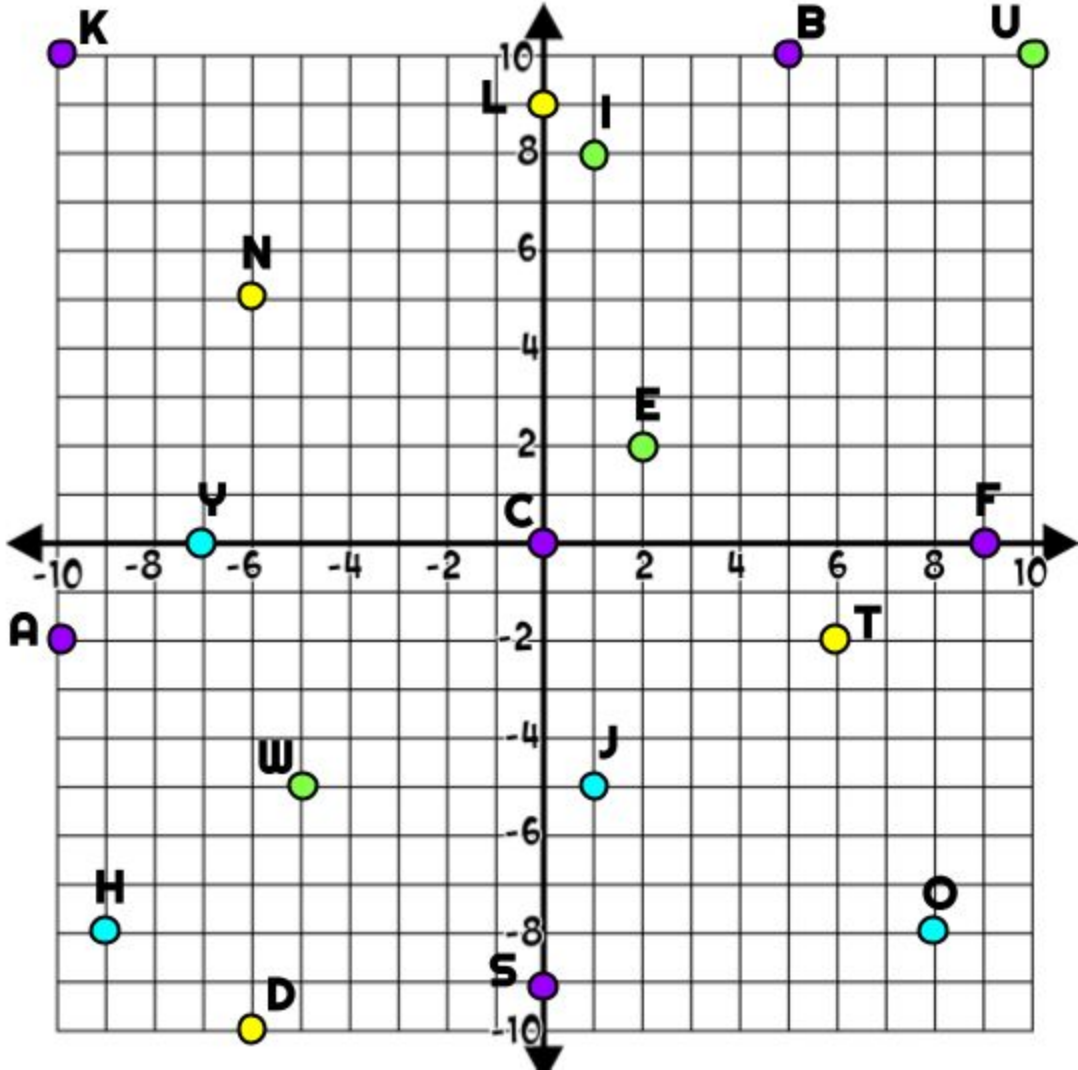

A man was walking in the middle of a field and it started to rain.

He had no umbrella and no hat, but not a single hair on his head got wet.

How is this possible?

(-9, -8)	(2, 2)	(1, 8)	(0, -9)

(5, 10)	(-10, -2)	(0, 9)	(-6, -10)

!

3.

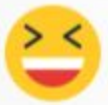

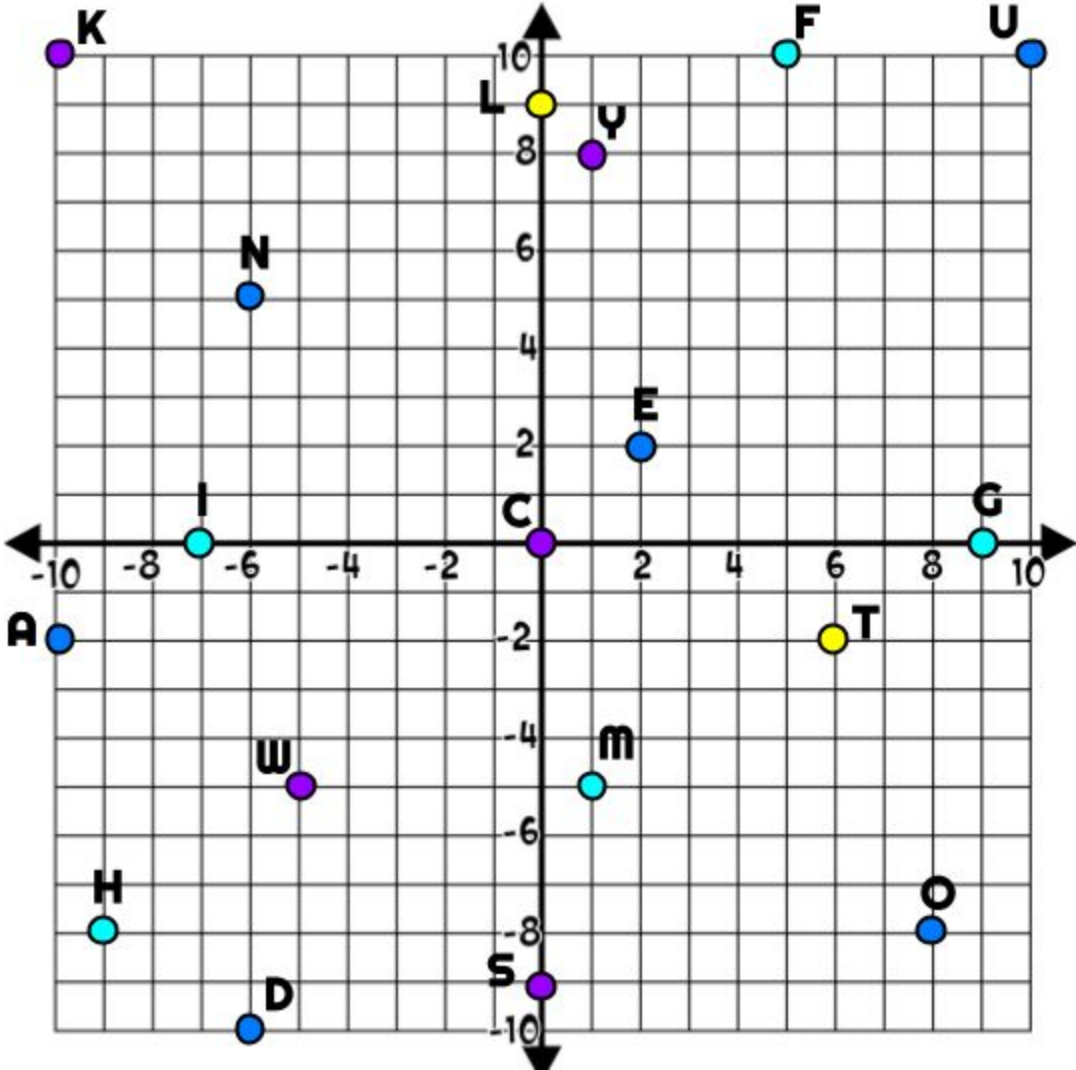

WHAT DID THE SAND SAY TO THE TIDE WHEN IT CAME IN?

(0, 9)	(8, -8)	(-6, 5)	(9, 0)

(6, -2)	(-7, 0)	(1, -5)	(2, 2)

(-6, 5)	(8, -8)	(0, -9)	(2, 2)	(-10, -2)	!

1.

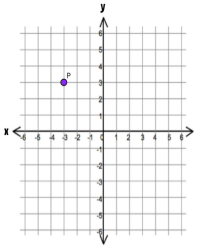

What are the coordinates of Point P?

- (-3, 3)
- (3, 3)
- (3, -3)
- (-3, -3)

2.

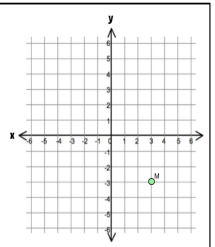

What are the coordinates of Point M?

- (-3, 3)
- (3, -3)
- (-3, -3)
- (-3, 0)

3.

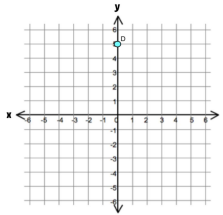

What are the coordinates of Point D?

- (0, 4)
- (5, 5)
- (5, 0)
- (0, 5)

4.

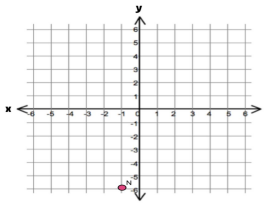

What are the coordinates of Point N?

- (-6, -1)
- (-1, -6)
- (6, 1)
- (1, 6)

5.

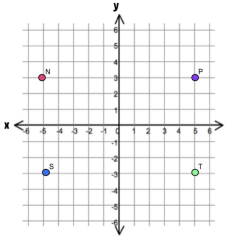

Which point is at these coordinates?

(5, 3)

- N
- P
- S
- T

6.

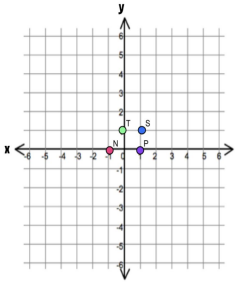

Which point is at these coordinates?

(1, 0)

- N
- P
- S
- T

7.

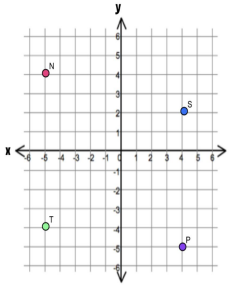

Which point is at these coordinates?

(-5, 4)

- N
- P
- S
- T

8.

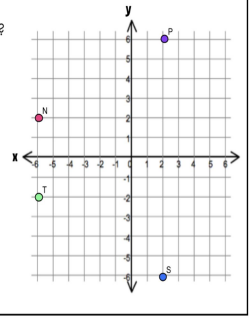

Which point is at these coordinates?

(2, -6)

- N
- P
- S
- T

Friday

Patterns and Algebra

LEARNING INTENTIONS AND SUCCESS CRITERIA

Complete and write number sentences involving multiplication and division, including those involving simple fractions or decimals.		Complete and write number sentences involving multiplication and division, including those involving simple fractions or decimals.	
I can complete simple number sentences by finding the missing number.	I can complete number sentences involving multiplication and division	I can complete number sentences involving simple fractions and decimals.	I can use algebraic symbols when completing missing number sentences.

Yellow	Green	Blue	Purple

IGNITION ACTIVITY

Which number doesn't belong

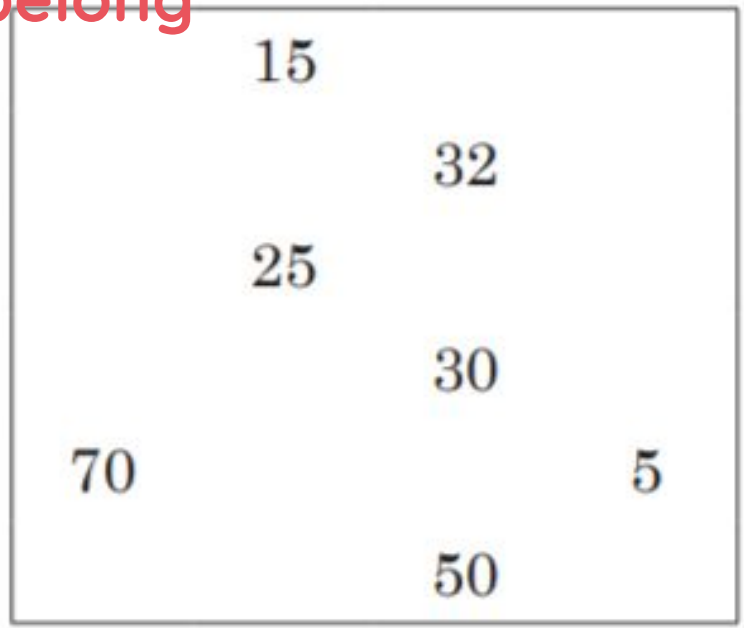

All but one of these numbers are part of a sequence.

How could you describe this sequence of numbers?
Which number doesn't belong to this sequence? Why?

Answer:

Yellow	Green	Blue	Purple

NEWMAN'S PROBLEM INVESTIGATION

Kathy is thinking of a number. The number is less than 12. When the number is divided by 2 the answer is an odd number. When it is divided by 3 the answer is an even number. What number is Kathy thinking of?

[redacted]

Yellow	Green	Blue	Purple

Number sentences to match word problems

6 Write a number sentence to solve the problems. The first one is done for you.

a Double the number and add 6 to get 14.	$\boxed{4} \times 2 + 6 = 14$
b Multiply the number by 3 and subtract 7 to get 5.	
c Subtract 5 from the number and add 8 to get 10.	
d Divide the number by 5 and add 3 to get 7.	
e Multiply the number by 4 and divide by 3 to give 8.	
f Add 5 to the number and multiply by 7 to get 56.	
g Subtract 15 from the number and divide by 5 to get 3.	
h Add 3 to the number, take away 5 and multiply by 9 to get 63.	

7

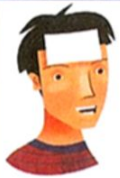

Think of a secret number and write some clues so that a friend can work out your secret number.

LET'S WORK TOGETHER TO SOLVE THESE PROBLEMS

Yellow	Green

$2 \times 3 = 4 + \square$

$2 \times 4 = 4 + \square$

$2 \times 5 = 4 + \square$

$2 \times 6 = 4 + \square$

$2 \times 7 = 4 + \square$

Blue	Purple

$8 \times \square = 8.8$

$8.8 \div 8 = \square$

$\square \times 2.2 = 17.6$

$17.6 \div \square = 2.2$

$17.6 \div 2.2 = \square$

Yellow	Green	Blue	Purple

What about if we had the operation signs missing, rather than the numbers.

$$8 \square 4 = 6 \square 6$$

Yellow	Green	Blue	Purple

Work out the missing operation signs to make the number sentence correct.

$6 \square 2 = 4 \square 4$

$6 \square 2 = 4 \square 3$

$6 \square 2 = 4 \square 2$

$6 \square 2 = 4 \square 1$

Yellow	Green	Blue	Purple

Constructing Number Sentences

Extension activities

Lesson 4: Constructing Number Sentences

Students make up a set of clues about a number.
Restrict them to five or six clues, but specify that there must only be one number that fits the clues.
Students construct more complex number sentences about numbers.

- $25 = 4 \times 5 + 5$
- $35 - 5 - 5$
- $100 \div 2 - 25$

Make up three different number sentences for the number 50.

1.

2.

3.

Make up three different number sentences for the number 80.

1.

2.

3.

INDEPENDENT ACTIVITIES - Year 5 and 6

Yellow Complete the following questions	Green Complete the following questions
a) 22 + _____ = 55	a) 82 + 18 = 5 x _____
b) _____ x 5 = 150	b) 125 - _____ = 4 x 5
c) 20 x _____ = 80	c) _____ - 16 = 32 + 8
d) 122 + _____ = 126	d) 120 ÷ 4 = _____ - 15
e) 189 - _____ = 120	e) 30 x 2 = 120 ÷ _____
f) _____ + 56 = 135	f) 45 - _____ = 5 x 3
g) 49 ÷ _____ = 7	g) 180 ÷ _____ = 9 x 10
h) 12 x _____ = 144	h) 220 - 50 = 170 x _____
i) _____ + 11 x 3 = 66	i) 300 - 50 - 30 = _____ x 2

Blue Purple

Using algebraic expressions

How to Solve an Equation

There is no "one perfect way" to solve all equations.

A Useful Goal

But we often get success when **our goal** is to end up with:

$$\mathbf{x} = \textit{something}$$

In other words, we want to move everything except "x" (or whatever name the variable has) over to the right hand side.

Example: Solve $3x-6 = 9$

Start with:	$3x-6 = 9$
Add 6 to both sides:	$3x = 9+6$
Divide by 3:	$x = (9+6)/3$

Now we have **x = *something***,

and a short calculation reveals that **x = 5**

INDEPENDENT ACTIVITIES

Blue - YEAR 6
Complete the following questions

$\square + 96 = 302$

$17.8 + \square = 64$

$\square - 317 = 508$

$67.3 - \square = 48.5$

$\square \times 31 = 1736$

$2.5 \times \square = 11.75$

$\square \div 56 = 47$

$86.7 \div \square = 10.2$

$347 + \square = 628$

Purple - EXTENSION
Complete the following questions

1) $4x - 1 = 31$
2) $3x - 4 = 29$
3) $6x - 5 = 31$
4) $8x - 2 = 46$
5) $2x - 7 = 21$
6) $7x - 3 = 18$
7) $9x - 4 = 32$
8) $5x - 1 = 64$
9) $12x - 9 = 39$
10) $2x - 1 = 2$
11) $4x - 8 = 10$
12) $15x - 2 = 3$

ANSWERS	
1.	
2.	
3.	
4.	
5.	
6.	
7.	
8.	
9.	
10.	
11.	
12.	

REFLECTION - NAPLAN Questions

What is the missing number?

6 x [ ] = 3 x 10

10 x 2 has the same value as

Move the smiley face to the correct answer

5 + 5 + 2.

5 x 5 x 2.

5 x 2 x 2.

5 x 2 + 2.

5, 11, 17, 23, 29, 35, ...

Move the smiley face to the correct answer

If this number pattern is continued for a long time, which of these numbers will be written down?

595

599

601

603

Integrated unit

Week 3

MINDSET MONDAY

Challenging your mindset

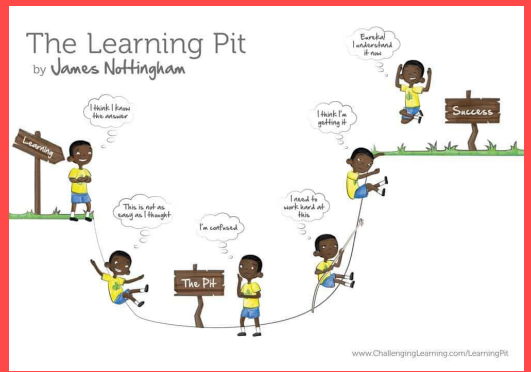

LEARNING INTENTION:

You will learn about fixed and growth mindsets, as it will remind you to put in effort to improve your skills.

SUCCESS CRITERIA:

You will be able to apply your understanding of fixed and growth mindsets to your own life to help you improve your skills and increase your ability.

DID YOU KNOW?

Psychologist Carol Dweck’s growth mindset theory emphasises the importance of believing in our capacity to grow our skills and abilities, as opposed to having a fixed set of skills. Having a growth mindset means you believe that you can develop your abilities by working hard. It is important that you understand you can always progress from where you are now.

RESEARCH

Research examples of famous people who have had to work hard to get where they are. Write a summary of what you found and present it digitally on the next slide or hard copy.

YOUR TASK:

Create your own, or research existing sayings or quotes that you can repeat to yourself when something feels to hard or you face a challenge. You might choose to display it on a slide in the slideshow or create your own hand drawn poster. On the following pages you will see some examples of famous quotes for inspiration...

“Mistakes are proof that you are trying.”

—Unknown

"Success is not an accident.
Success is a choice."

—Stephen Curry

"There is a difference between not knowing and not knowing yet."

—Sheila Tobias

"In the middle of difficulty lies opportunity."

—Stephen Curry

"Just because you haven't found your talent yet doesn't mean you don't have one."

—Kermit the Frog

YOUR TURN...

THINK ABOUT IT FRIDAY

Challenging your mindset

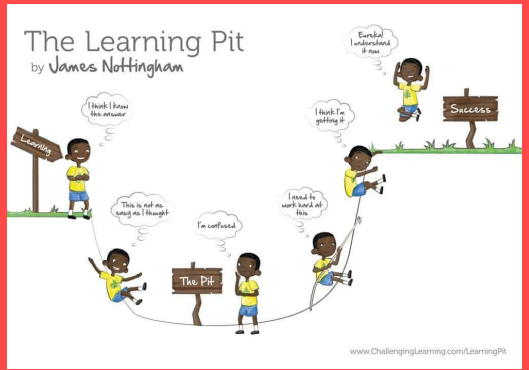

LEARNING INTENTION:

You will learn about fixed and growth mindsets, as it will remind you to put in effort to improve your skills.

SUCCESS CRITERIA:

You will be able to apply your understanding of fixed and growth mindsets to your own life to help you improve your skills and increase your ability.

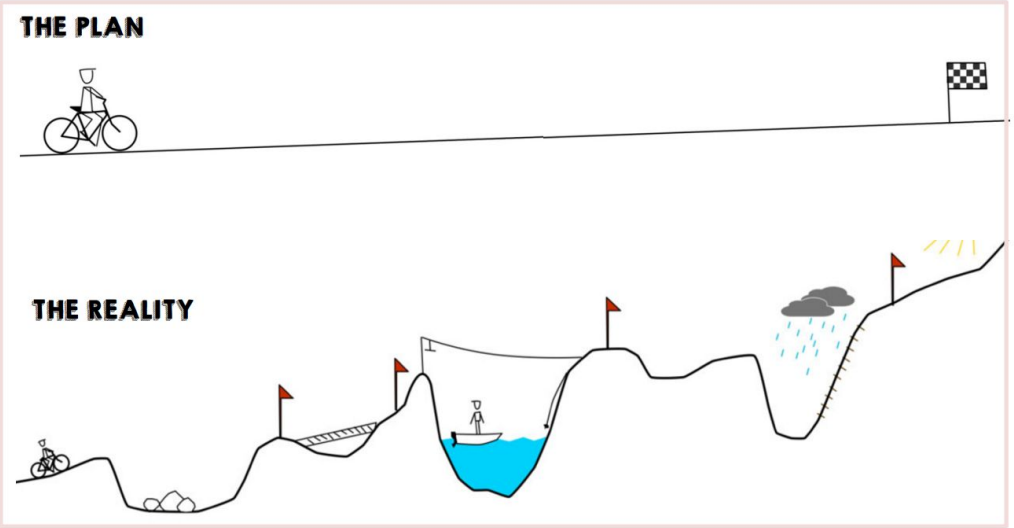

Explain what is meant by the statement 'success is not linear' using the below graphic:

Write your answer here...

HOW DO I DEFINE success?

To experience success is to achieve your desired outcome. What success actually looks like long term, however, is different for everyone. What is your definition of success? Do you measure it by happiness, wealth, academic achievement, health, or family?

Identity the key rules for life as outlined by US Navy Admiral, William H. McRaven in his 2014 speech:

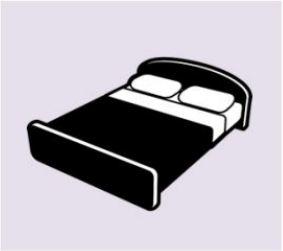

Write here...

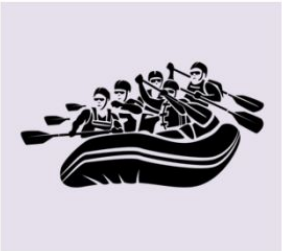

Write here...

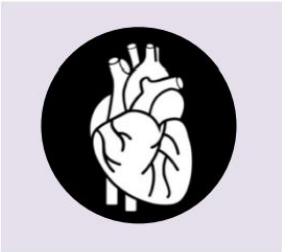

Write here...

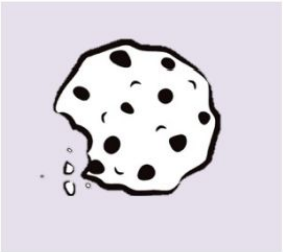

Write here...

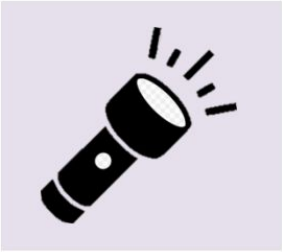

Write here...

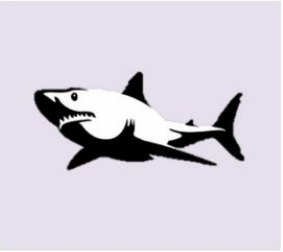

Write here...

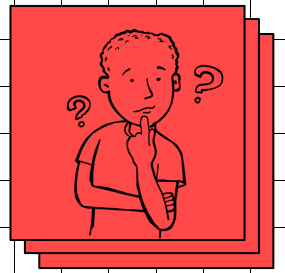

YOUR TASK:

You have reached the final day of online learning! Reflect on the past 9 weeks and use your experiences to help plan and guide what you want to achieve in the last 8 weeks of school this year. Year 5, this is your opportunity to set yourself up for success next year and Year 6, this marks your last term in Primary School. What legacy do you want to leave at Edgeworth?

Lessons I have learned:

Write here...

Previous life challenges I have experienced...

Write here...

Skills I want to develop

Write here...

Passions I have...

Write here...

Qualities I admire in other people...

Write here...

Goals I have for the future...

Write here...

Values I wish to focus upon

Write here...

Habits I wish to change or build

Write here...

Wellbeing Wednesday

Week 3

Wellbeing Wednesday

EDGEWORTH P.S.
DESIRE TO DO WELL

WELLBEING WEDNESDAY

Physical	Create your own obstacle course, dance routine or new game.	Spend some active time with your pets. Teach them some new tricks.	Design a new backyard game with modified equipment.
Creative	Make your own healthy treat. It could be fruit salad, a trail mix, muffin or slice.	Build your own pillow fort and spend some time in it with your siblings or teddies.	Listen to your favourite songs. Try and paint or draw how the music makes you feel.
Nature	Use natural materials to create an artwork.	Have a backyard picnic with some of your favourite picnic foods. You might even theme the event!	Go on a nature scavenger hunt. How many different leaves can you find?
Cognitive	Write a poem about how you are feeling and recite it to someone.	Help someone in your family fix something that's broken. What did you learn?	Spend 20 minutes reading something different aloud to a family member, pet or toy.
Social	Design and make a friendship bracelet.	Cook your favourite dish. Explain to the family what the steps were to make it.	Find a penpal (it could be a family member, friend or neighbour). Send them a letter in the mail.

Thursday Science

Week 3

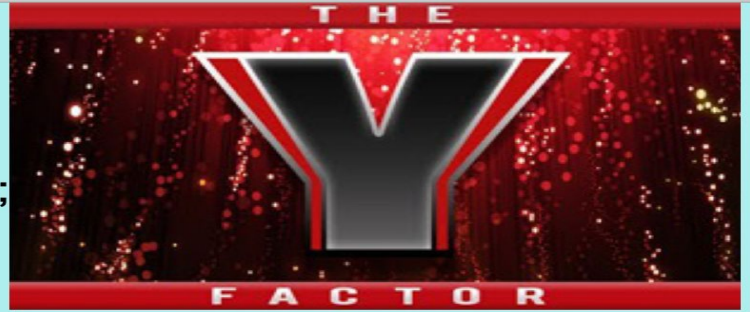

Make sure you have 3 different varieties of bread and their wrappers; including 1 yeast-free variety *(eg, chapatti, tortilla, roti, lavash)*

TWLH chart about micro-organisms

What we **think** we know	What we **want** to learn	What we **learned**	**How** we know

Copy this table into your Science books and discuss and fill in as much as you can as a class group.

Look at the different types of bread (still in wrappers so we can read the names on the labels). Have you ever eaten any of the breads before? Share the names of breads you like to eat.

Record responses on cards or paper strips to begin a word wall. Add words from different languages to the word wall if you find any throughout the topic.

Discuss a heading for this collection of words, for example, types of bread.

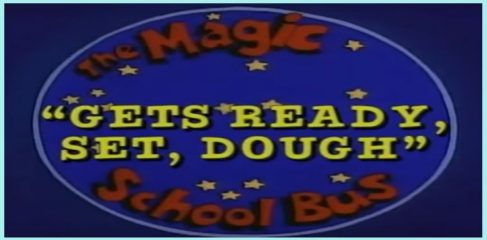

Today we'll be using our senses of sight, touch, smell and taste in making observations.

Why do you think it is important to get evidence from real observations?

You will also be looking at bread labels to find out more about the key ingredients in bread.

What are the various parts of a food label?

Name of the food, nutrition information, date marking, country of origin and ingredients list.

Australian food standards require ingredients to be listed in descending order of weight, so the major ingredient always comes first on the label.

Why is this information important?

For example, some people have food intolerances, allergies or special dietary requirements as followers of certain religions.

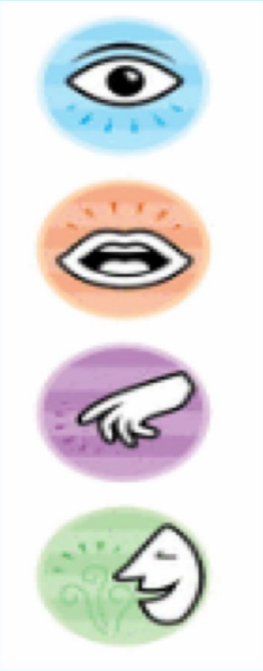

Example answers

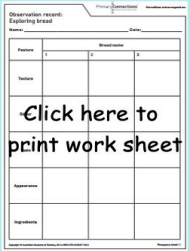

Observation record: Exploring bread

Name: _____ Date: _____

Feature	Bread name		
	1	2	3
Texture			
Appearance			
Ingredients			

Click here to print work sheet

Observe bread samples and bread labels. When you have completed your 'Observation record: Exploring bread' worksheet, discuss your findings. Focus attention on the differences between bread containing yeast and yeast-free breads.

Observation record: Exploring bread

Name: _____ **Date:** _____

Feature	Bread name		
	1	2	3
Texture			
Odour			
Taste			
Appearance			
Ingredients			

Copyright © Australian Academy of Science, 2014. ISBN 978 0 85847 310 2

Library with Mrs McPhan

Week 3

The Great Desert Island STEM CHALLENGE

Library

Term 4, Week 3

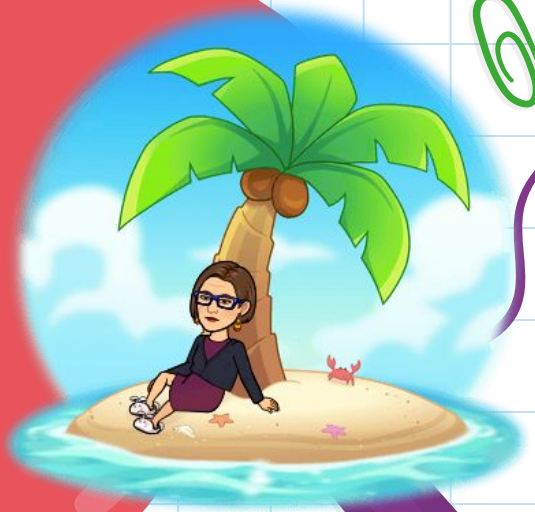

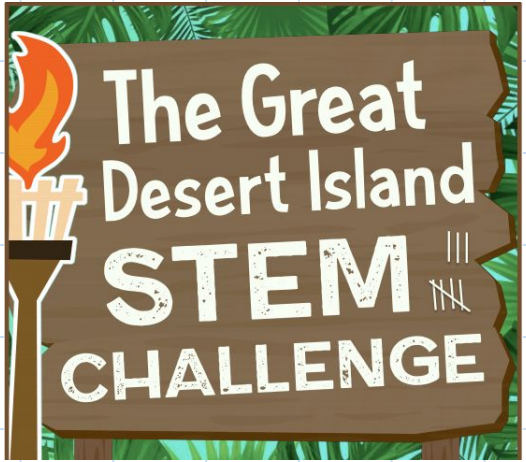

Not so long ago, a group of adventurous travelers set sail for a week on the open seas. The skies were clear and blue. The water peaceful and calm - The ideal conditions for a relaxing voyage.

Unfortunately, on the second night, a great storm came upon the group while they slept in the cabin below deck. The violent storm tossed the passengers from one side of the ship to the other. The captain tried to take control but was knocked overboard by a massive wave!

Eventually, the ship came to a crashing halt when the storm threw it onto the rocky shore of a deserted island. Sadly, only one traveler survived the ordeal - Sir Harley Houndstooth III. He dragged himself onto the beach and looked around, wondering what to do next.

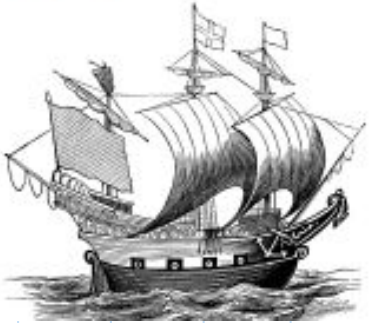

It is now your job to help him survive the island and get back to the civilized world. Are you up to the challenge?

Day 7: Today marks one week in this rotten place. It is hot, dangerous, and lonely. Oh, how I wish to go home! I wonder if anyone knows what happened to our ship or is looking for survivors. Surely my family misses me by now. If there is any hope of being rescued, I must let someone know that I am here.

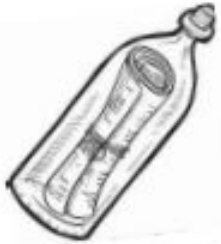

Perhaps I could send a message in a bottle. Does that really work? I must try. It's my only chance. If I could just find a bottle of some sort...

STEM Challenge - Message in a bottle

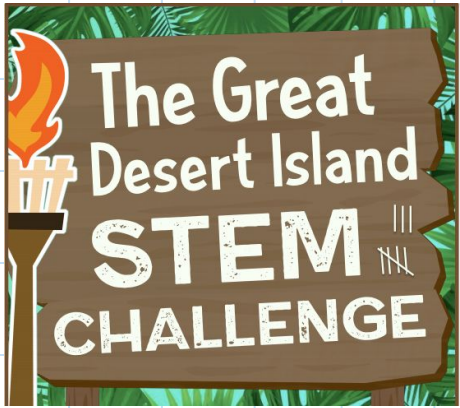

Plan, design and build a watertight container that will float.

Design a waterproof container

Your container must :

- Have a labelled plan that you have designed and followed when constructing.
- Be watertight - test your container in water to make sure water cannot get inside it.
- Floats on water - remember if it sinks, no one will find our message asking for help!

Suggested Materials:

- foil
- plastic wrap
- toilet paper rolls
- paper
- masking tape
- straws
- scissors
- rulers
- tub of water

Draw your plan here:

This is our last lesson working from home.

Our library unit of work will continue at school.

See you next week!

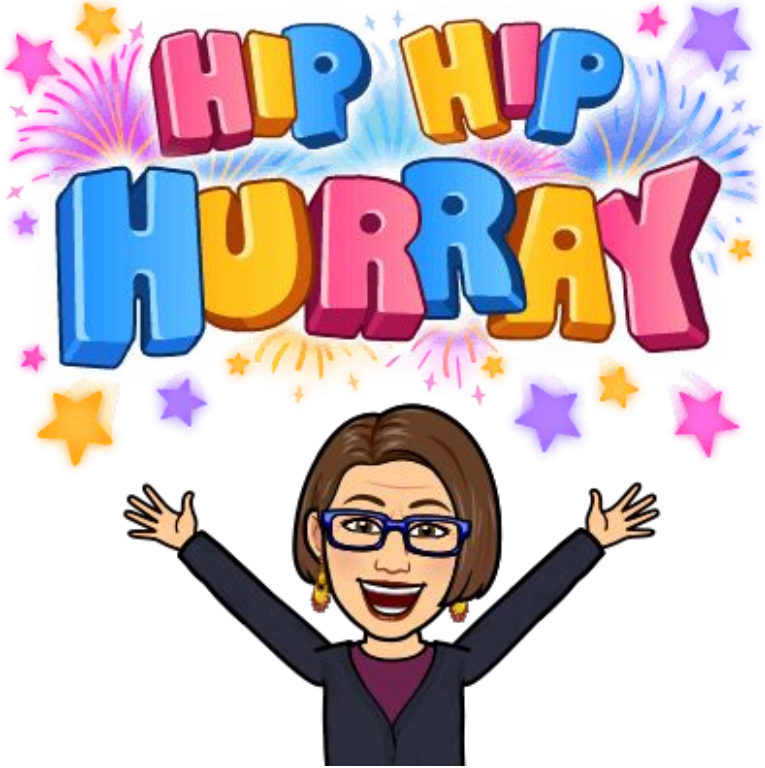